puzzle 1

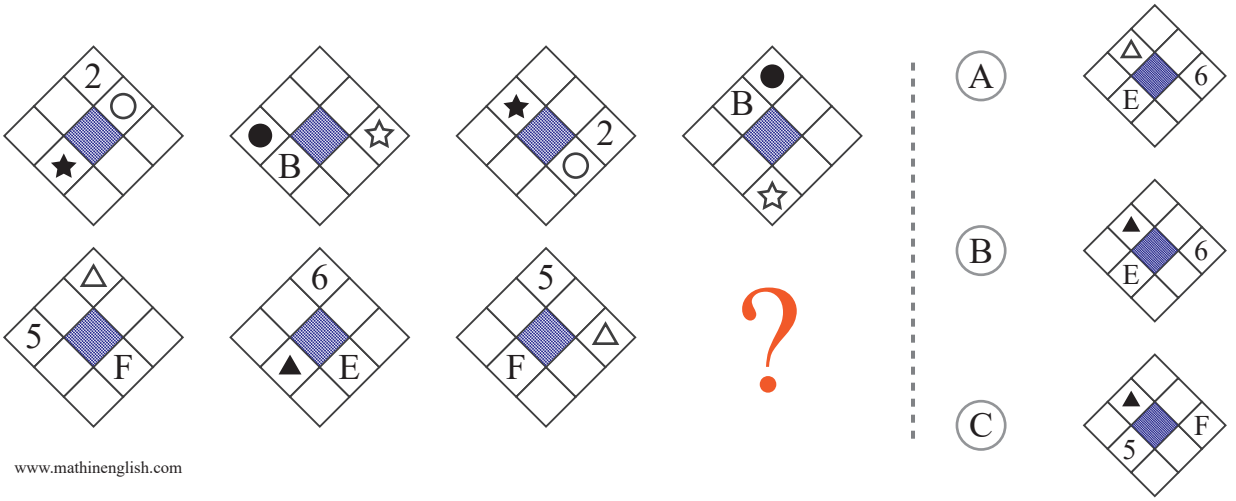

Which option completes this pattern ?

www.mathinenglish.com

puzzle 2

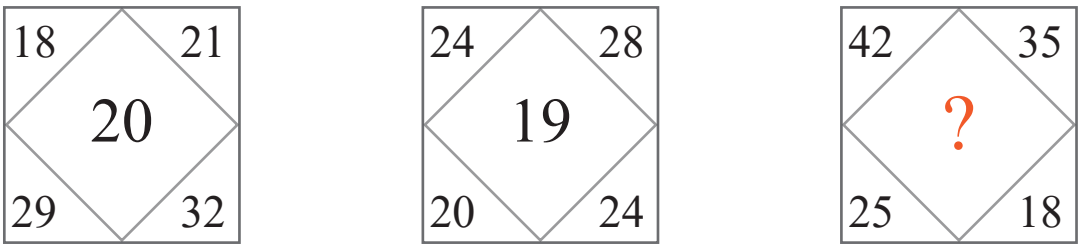

Which number completes the puzzle ?

www.mathinenglish.com

puzzle 3

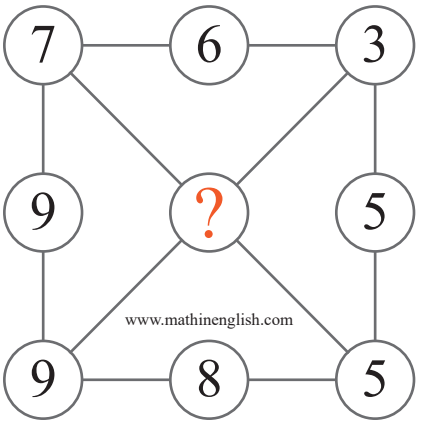

What is the missing number in the following sequence ?

www.mathinenglish.com

puzzle 4

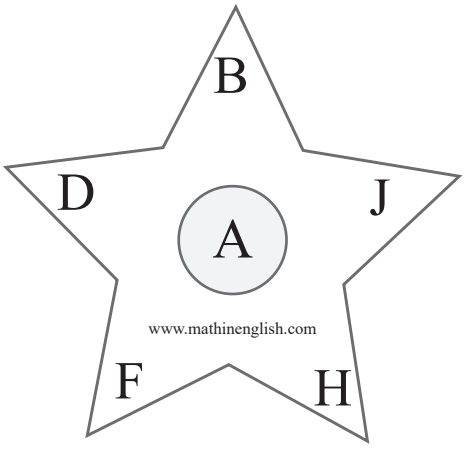

Which letter is the odd one out?

www.mathinenglish.com

copyright: www.mathinenglish.com

Answer to brain teasers

puzzle 1 : B
Each symbol rotate 5 steps around the center. Shapes alternate being shaded and non shaded. Letters change in numbers in each next diamond.

puzzle 2 : 25
Divide each pair of opposite numbers by 2 and subtract 5.

puzzle 3 : 7
Take the average of opposite numbers and add 1 to get the middle number.

puzzle 4 : A
A is the only letter with and odd letter number value.

copyright: www.mathinenglish.com