puzzle 1

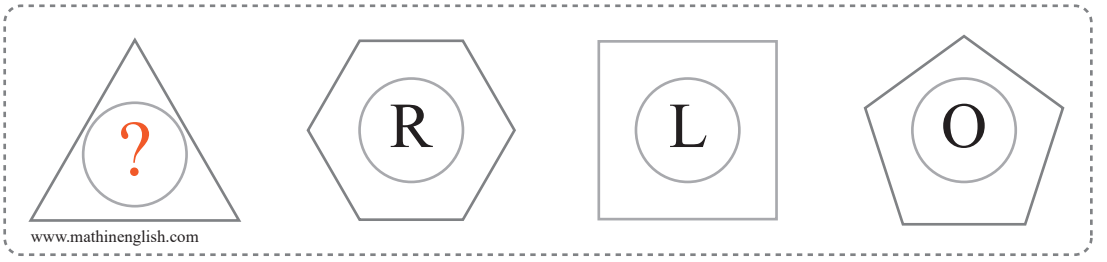

What is the missing letter in this pattern ?

puzzle 2

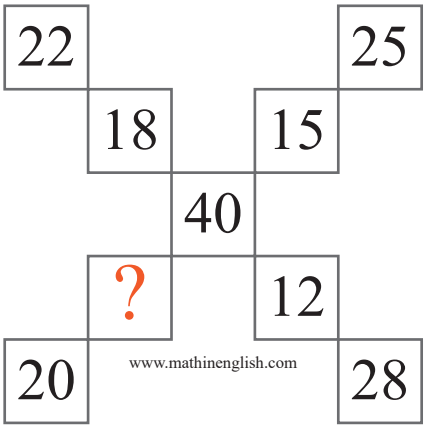

Which letter is missing here?

puzzle 3

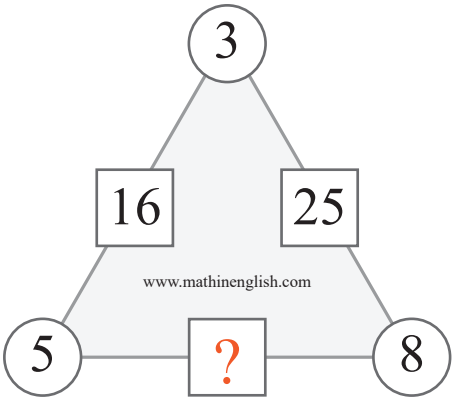

Which letter completes the pattern ?

puzzle 4

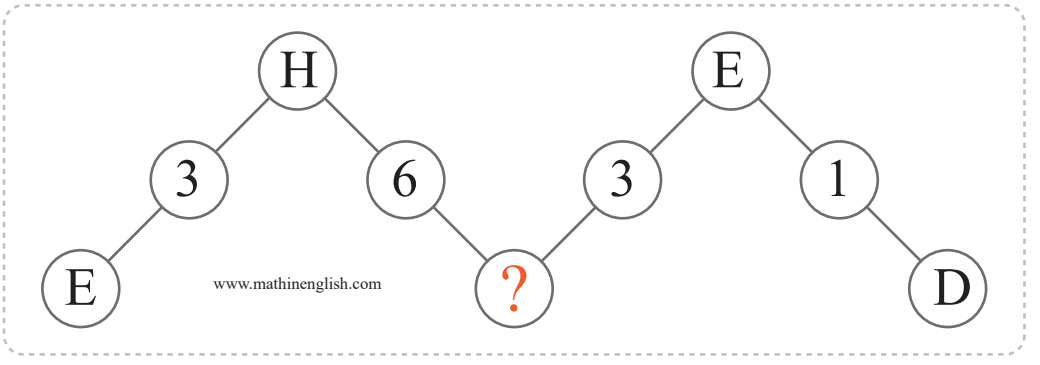

Which letter completes the sequence ?

copyright: www.mathinenglish.com

Answer to brain teasers

puzzle 1 : I
Multiply the number of sides of each shape by 3 to get the letter value.

puzzle 2 : 20
Each 'leg' adds up to 40, the middle number.

puzzle 3 : 41
Multiply the opposite corner numbers and add 1 to the product.

puzzle 4 : B
The middle numbers are the difference between the 2 connecting letter values.

copyright: www.mathinenglish.com