puzzle 1

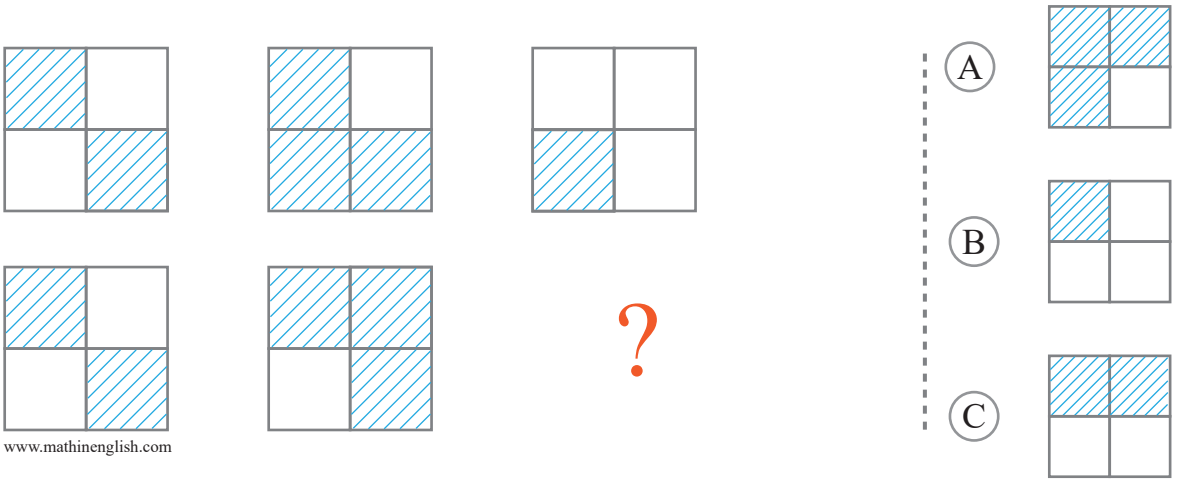

Which option completes this pattern ?

puzzle 2

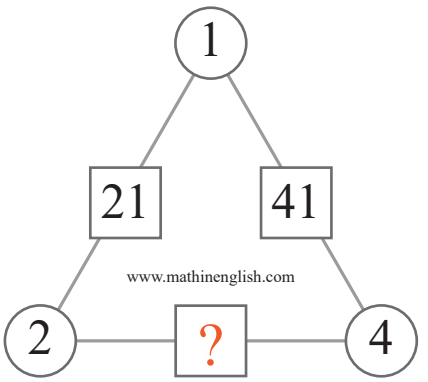

What is the missing number in this puzzle ?

puzzle 3

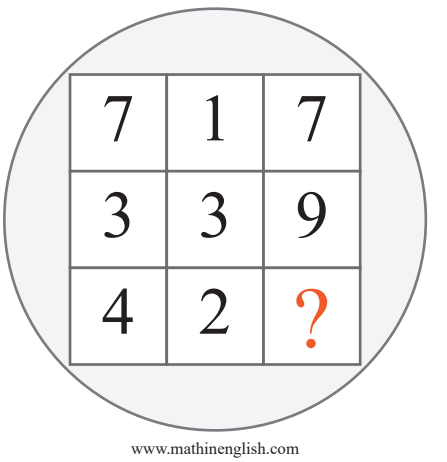

Which number completes the pattern ?

puzzle 4

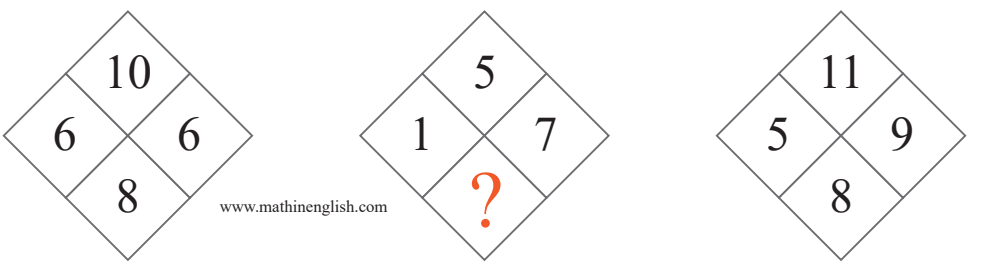

Which number completes this number sequence ?

copyright: www.mathinenglish.com

Answer to brain teasers

puzzle 1 : C
The sum of the shaded parts of the 1st and 3rd square form the middle square .

puzzle 2 : 42
The biggest number the 2 connecting digits can form is 42.

puzzle 3 : 8
4 times 2 equals 8.

puzzle 4 : 2
Divide the lower 3 cells in each diamond by 2 to get the top cell.

copyright: www.mathinenglish.com