puzzle 1

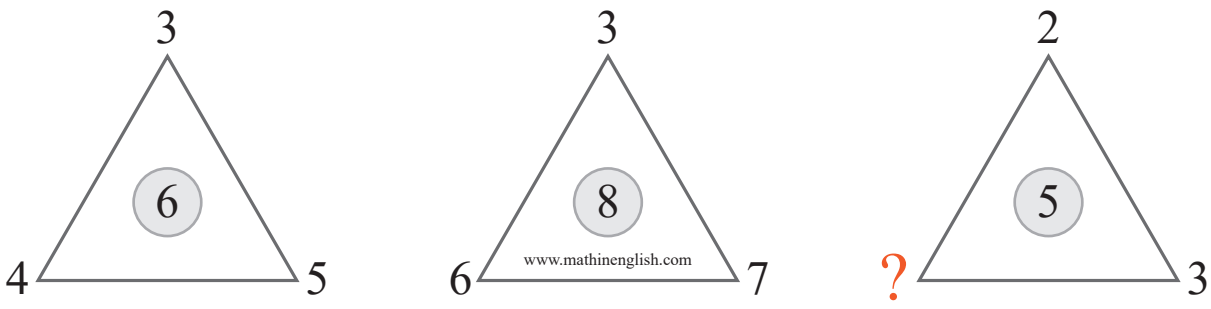

Which number needs to be added to the pyramid ?

puzzle 2

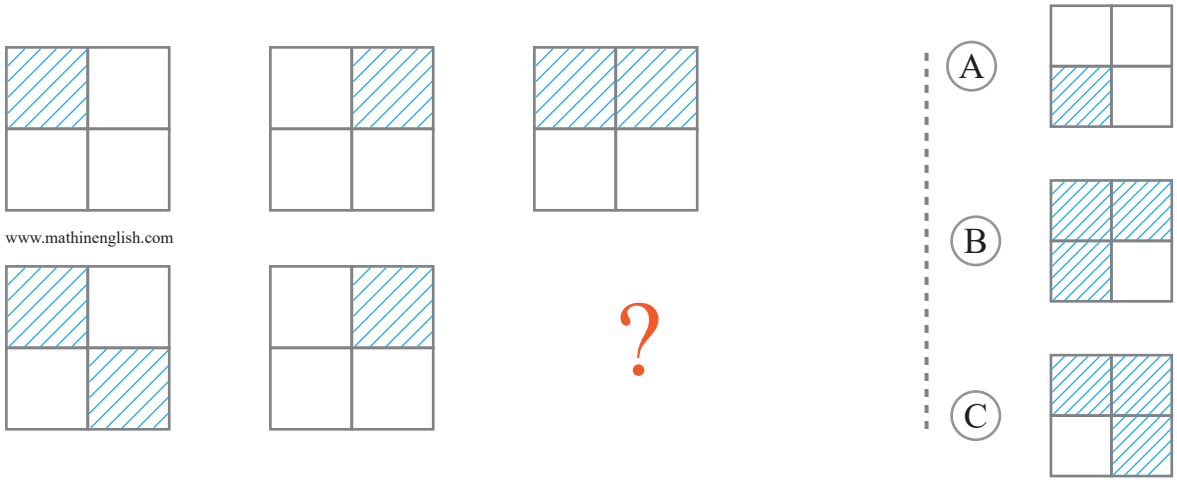

Which option is needed to complete this pattern ?

puzzle 3

Which number is the odd one out ?

16	48	64
12	8	80
36	42	4

www.mathinenglish.com

puzzle 4

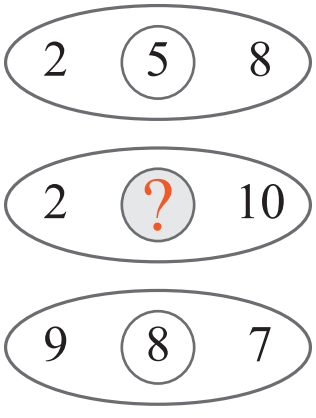

What is the missing number ?

www.mathinenglish.com

copyright: www.mathinenglish.com

Answer to brain teasers

puzzle 1 : 5
Divide the sum of the 3 corner numbers of the triangle by 2.

puzzle 2 : C
The shaded parts of the left and right squares in each row are added to form the shaded area of the 3rd square.

puzzle 3 : 42
42 is the only number that is not a multiple of 4.

puzzle 4 : 6
The average of the numbers on the left and the right.

copyright: www.mathinenglish.com