Shade a Percentage of Blocks

Name: _____ Score: _____

Shade a percentage of the blocks in each figure.

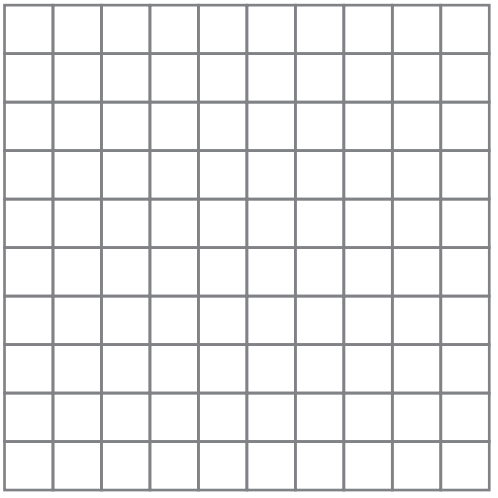

Shade 40 %

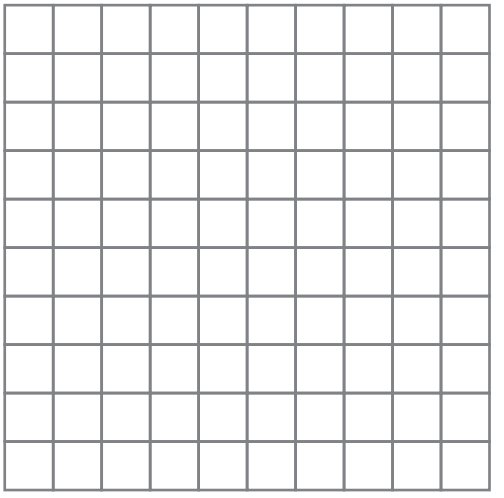

Shade 25 %

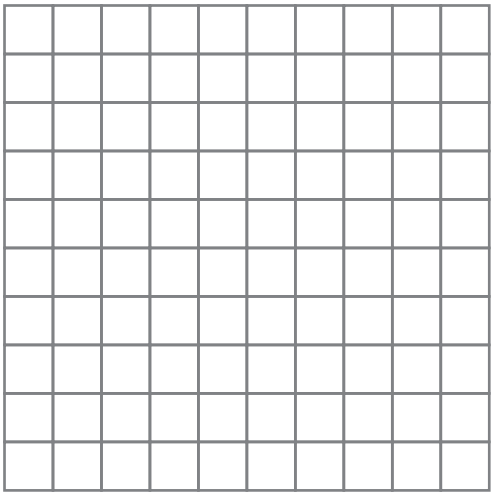

Shade 88 %

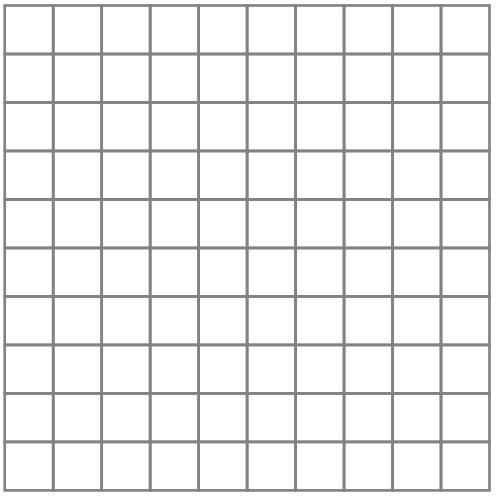

Shade 11 %

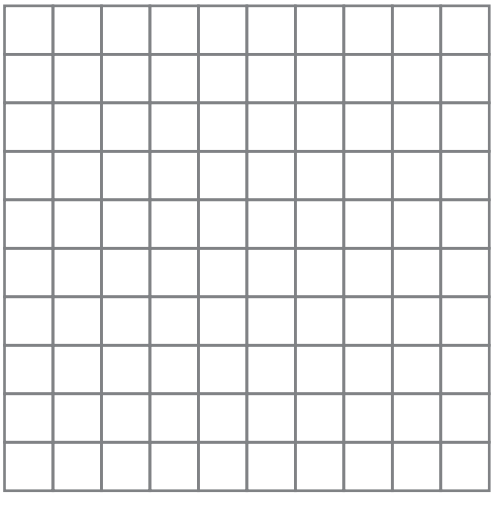

Shade 1 %

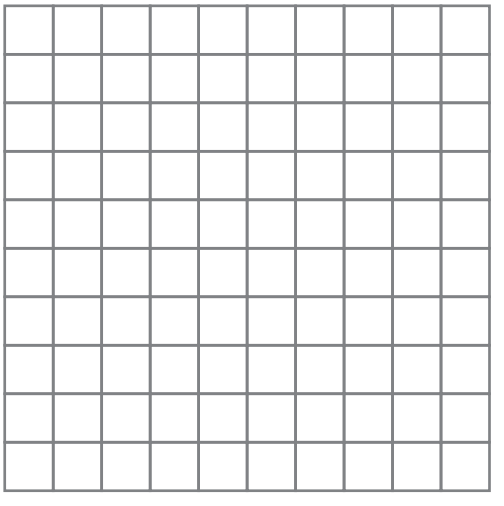

Shade 22 %

copyright: www.mathinenglish.com

Answers

N.B. A lot of different combinations are possible.

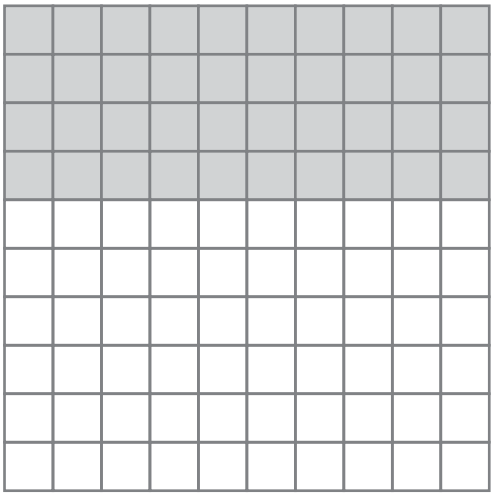

Shade 40 % = 40 blocks

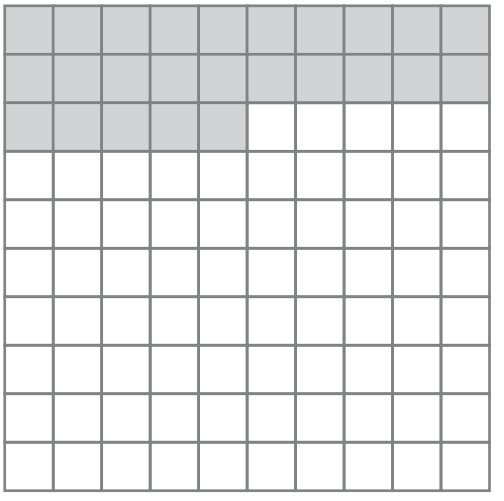

Shade 25 % = 25 blocks

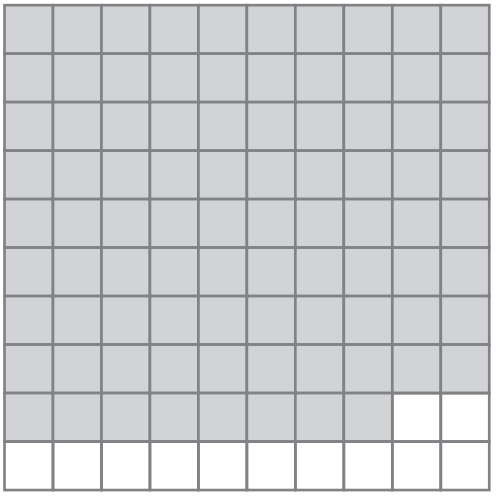

Shade 88 % = 88 blocks

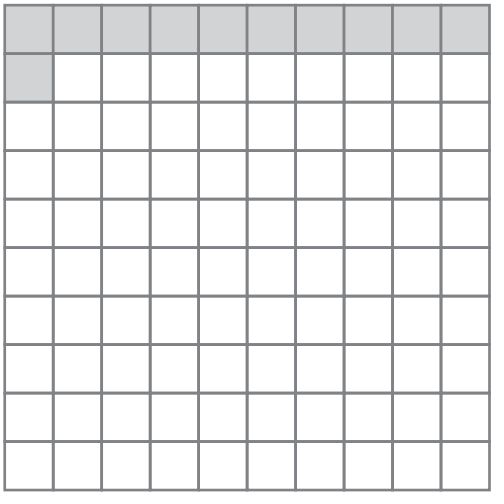

Shade 11 % = 11 blocks

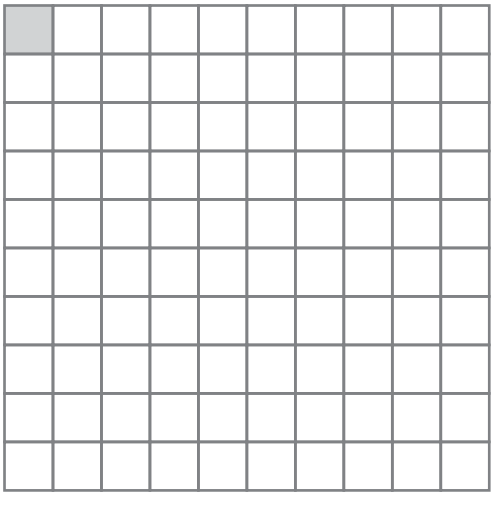

Shade 1 % = 1 block

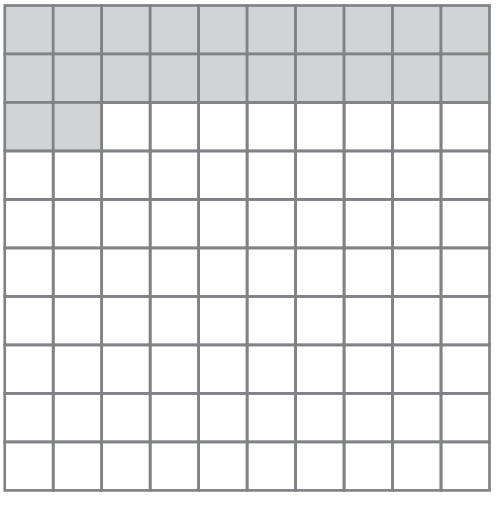

Shade 22 % = 22 blocks

copyright: www.mathinenglish.com