Shaded fractions in shapes

What fraction of each circle is shaded?

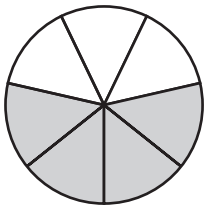

$\frac{4}{7}$

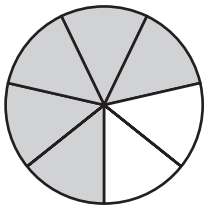

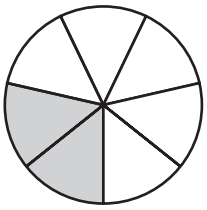

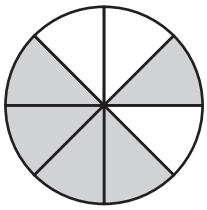

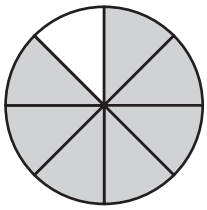

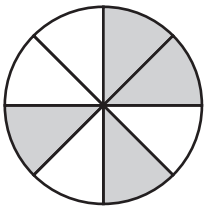

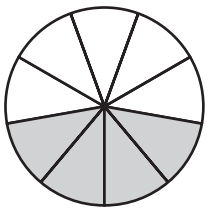

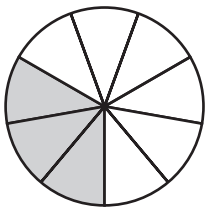

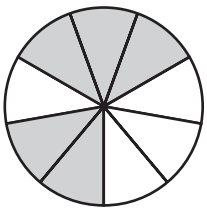

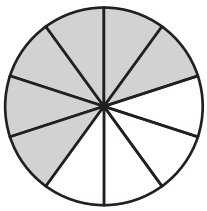

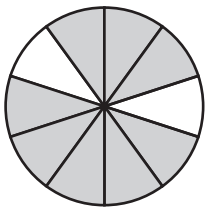

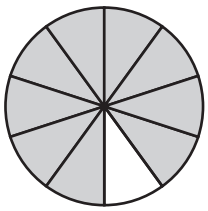

Shaded fractions in shapes

What fraction of each circle is shaded?

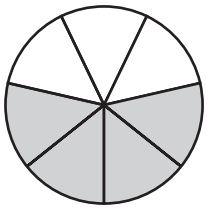

$\frac{4}{7}$

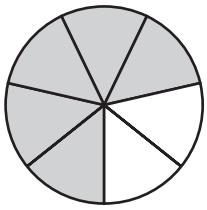

$\frac{5}{7}$

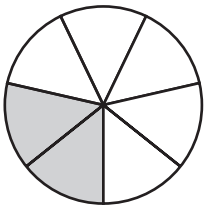

$\frac{2}{7}$

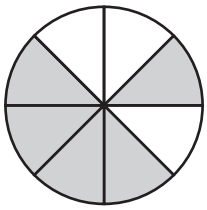

$\frac{5}{8}$

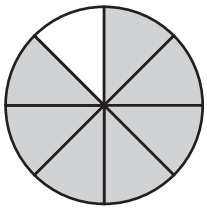

$\frac{7}{8}$

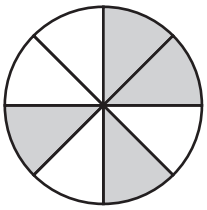

$\frac{4}{8}$

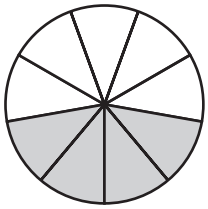

$\frac{4}{9}$

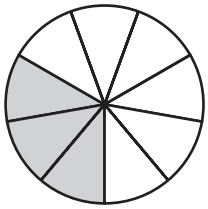

$\frac{3}{9}$

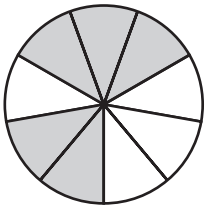

$\frac{5}{9}$

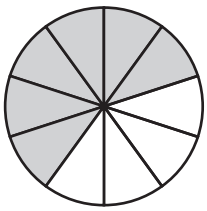

$\frac{6}{10}$

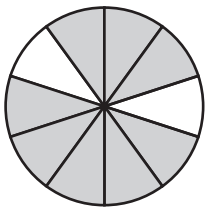

$\frac{8}{10}$

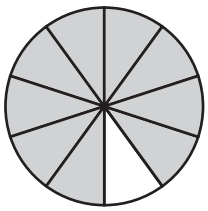

$\frac{9}{10}$