Shading dotted squares

Shade one half of the following squares.

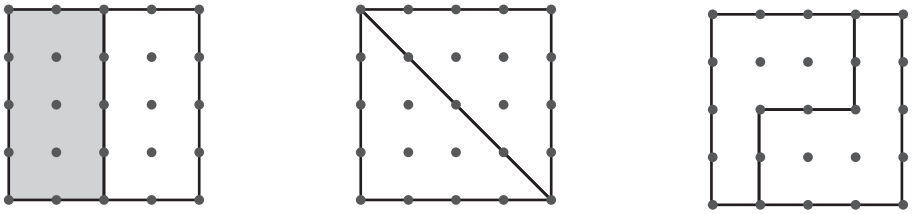

Shade three fourths of the following squares.

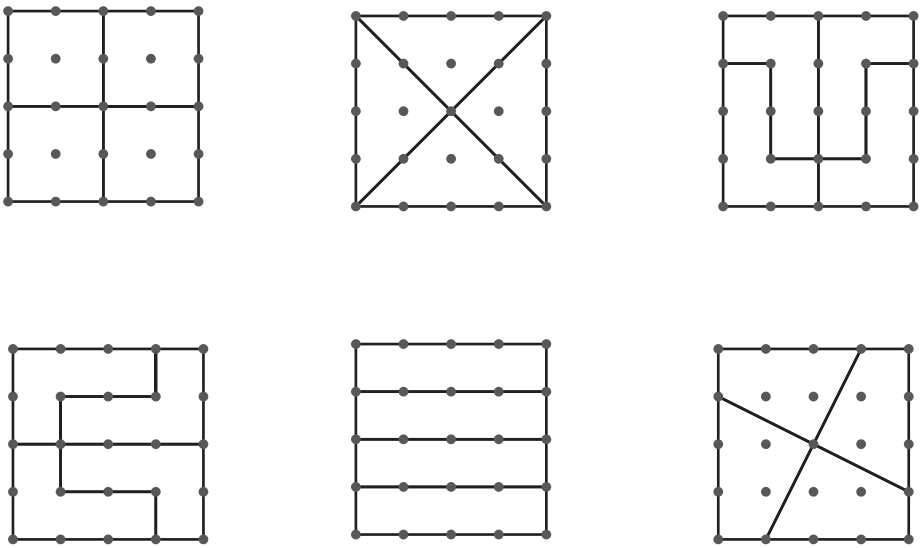

Shade six eighths of the following squares.

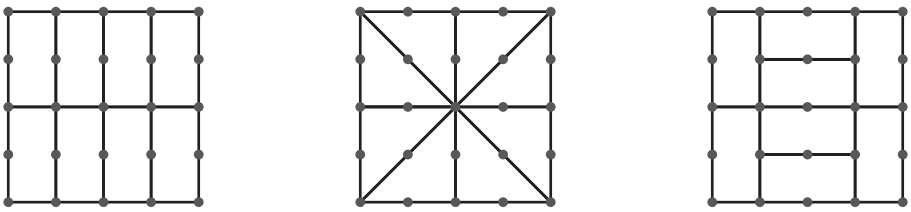

Shade one half of the following squares.

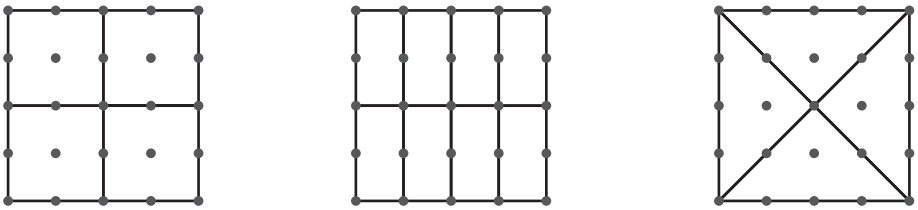

Shading dotted squares

Shade one half of the following squares.

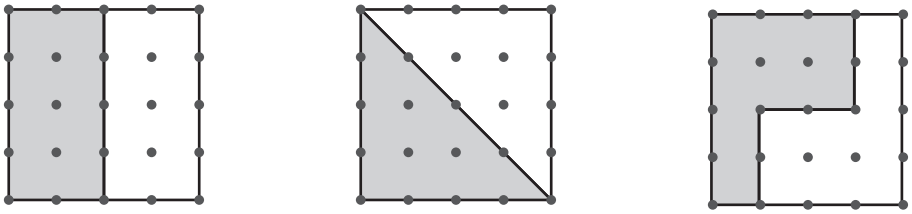

Shade three fourths of the following squares.

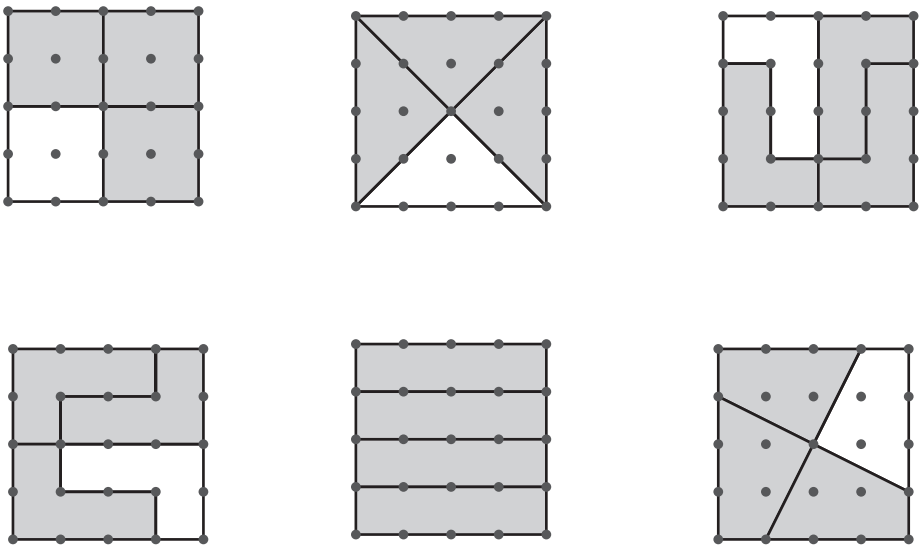

Shade six eighths of the following squares.

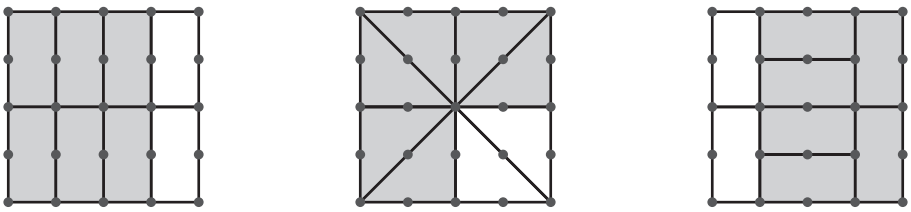

Shade one half of the following squares.

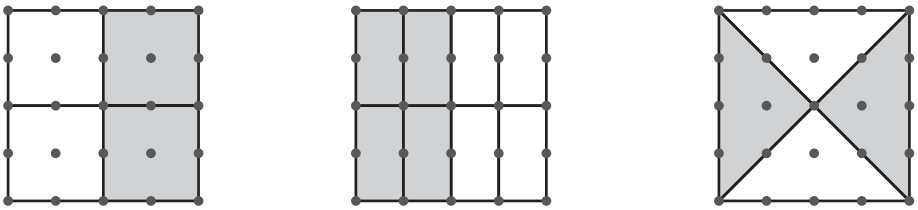