# Telling time to the half hour

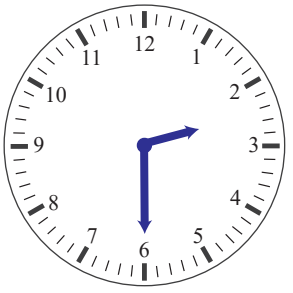

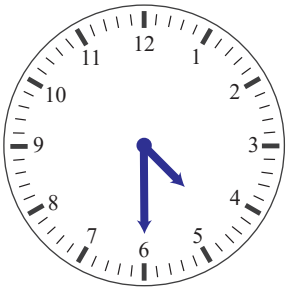

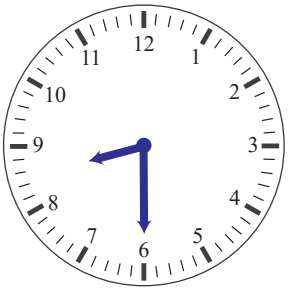

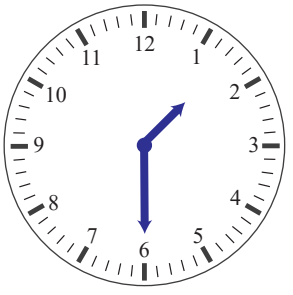

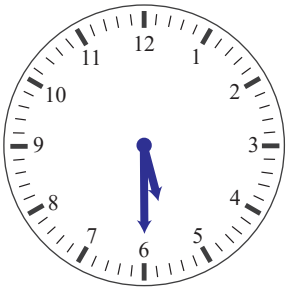

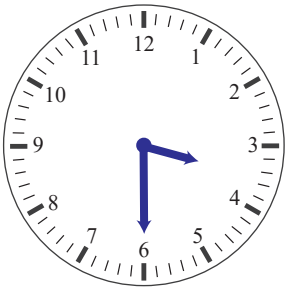

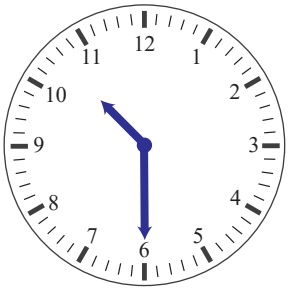

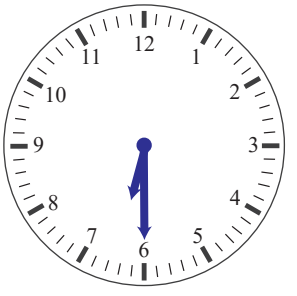

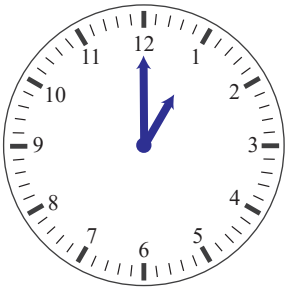

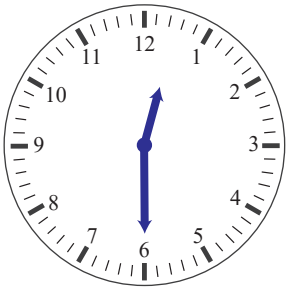

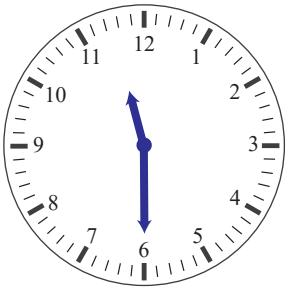

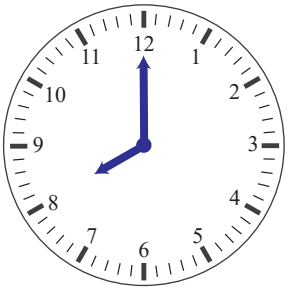

Tell the time on these clocks. Use *o' clock* and *half past*.

# Telling time to the half hour

Tell the time on these clocks. Use *o' clock* and *half past*.

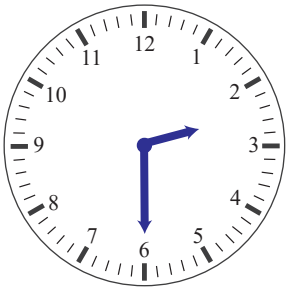

half past 2

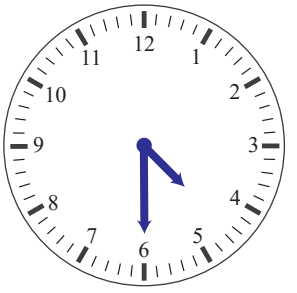

half past 4

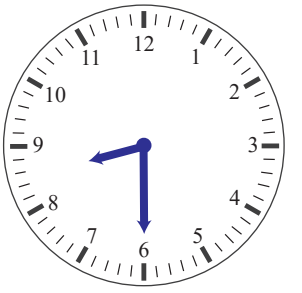

half past 8

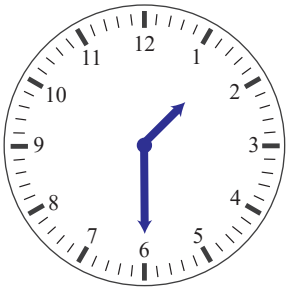

half past 1

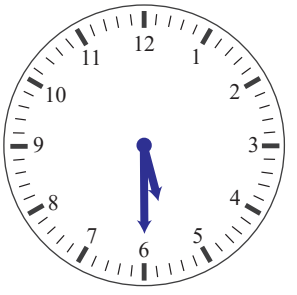

half past 5

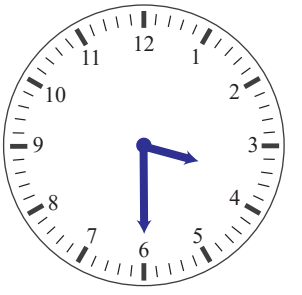

half past 3

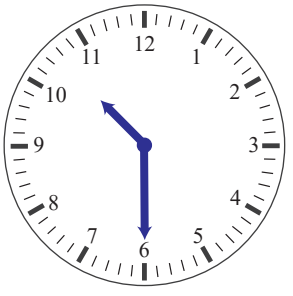

half past 10

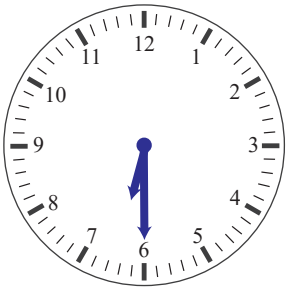

half past 6

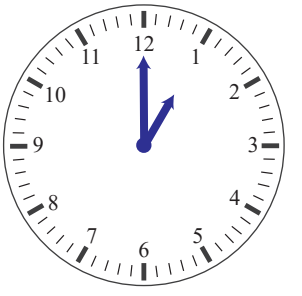

1 o' clock

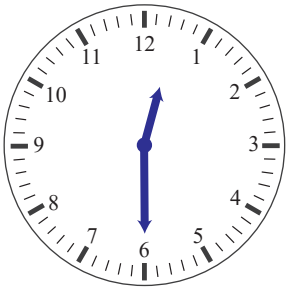

half past 12

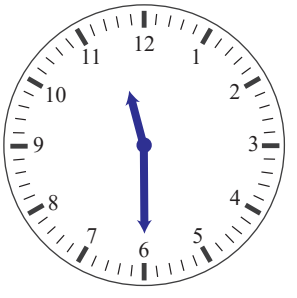

half past 11

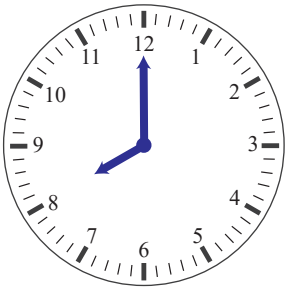

8 o' clock