How many groups ?

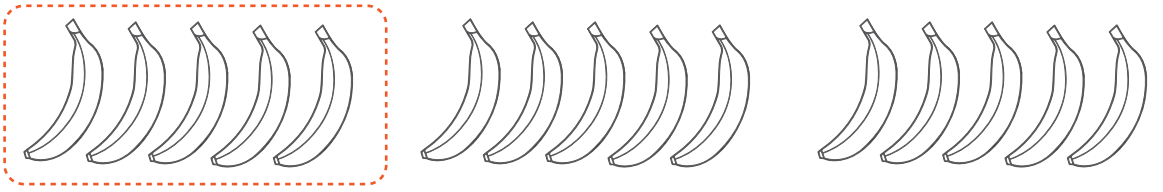

Circle groups of 5 bananas

How many bananas are there in total ? _____

How many groups of 5 bananas are there ? _____

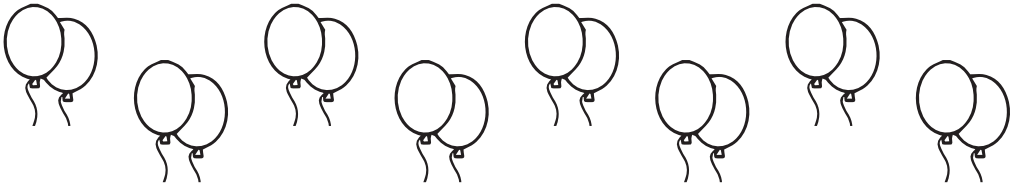

Circle groups of 2 balloons

How many balloons are there in total ? _____

How many groups of 2 balloons are there ? _____

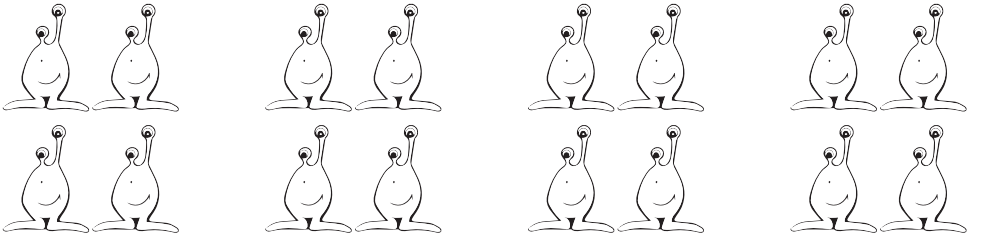

Circle groups of 4 aliens

How many aliens are there in total ? _____

How many groups of 4 aliens are there ? _____

How many groups ?

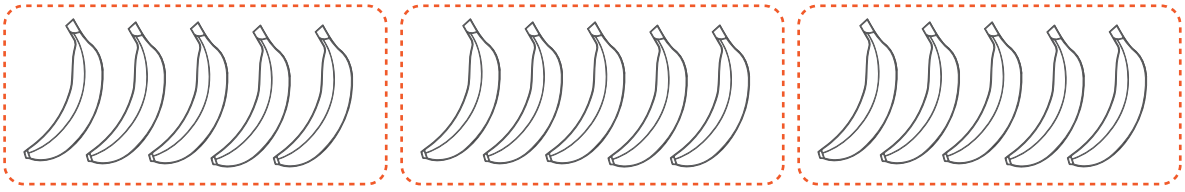

Circle groups of 5 bananas

How many bananas are there in total ? 15

How many groups of 5 bananas are there ? 3

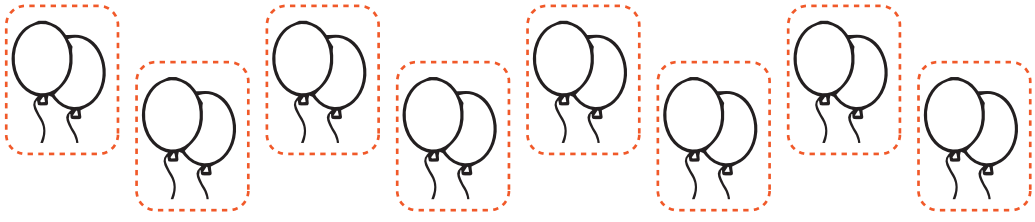

Circle groups of 2 balloons

How many balloons are there in total ? 16

How many groups of 2 balloons are there ? 8

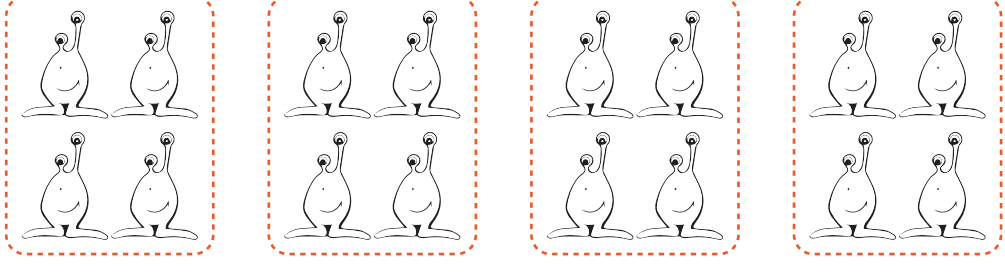

Circle groups of 4 aliens

How many aliens are there in total ? 16

How many groups of 4 aliens are there ? 4