Weighing fruits

What is the value of each fruit?

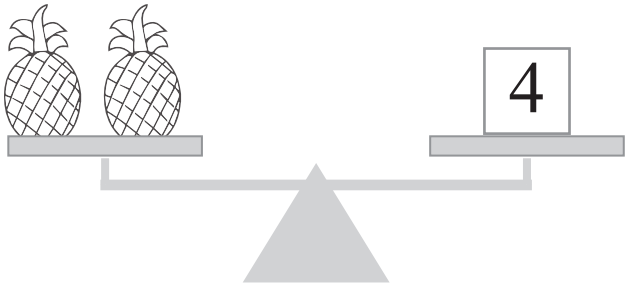

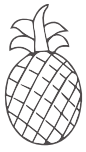

= _____

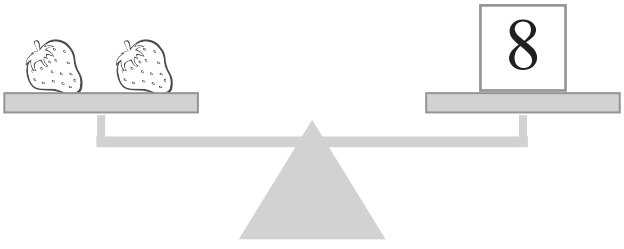

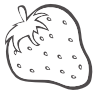

= _____

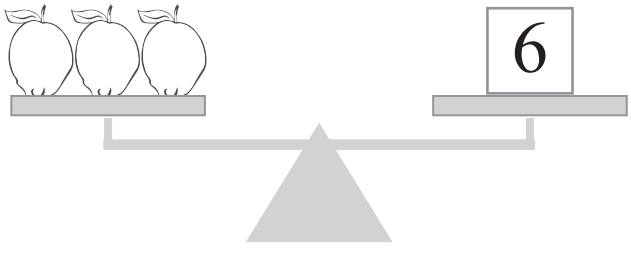

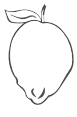

= _____

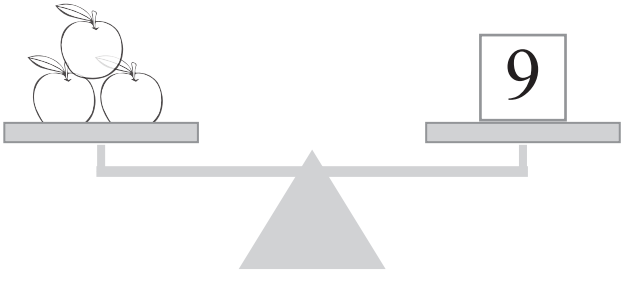

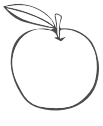

= _____

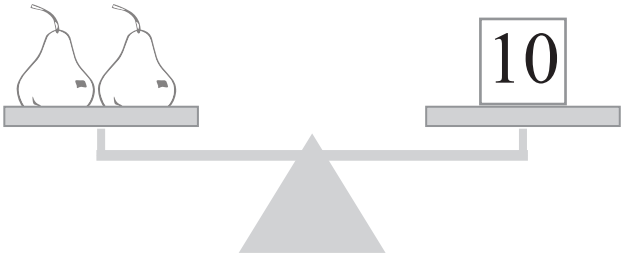

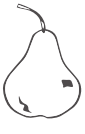

= _____

Weighing fruits

What is the value of each fruit?

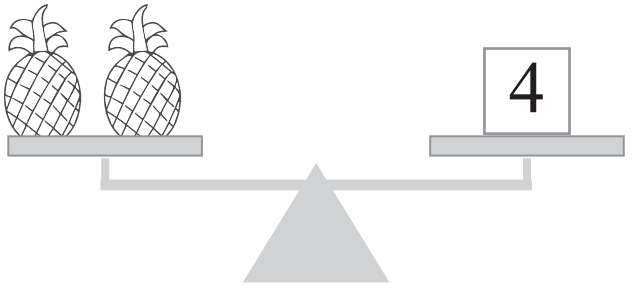

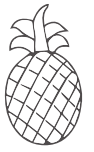 = 2

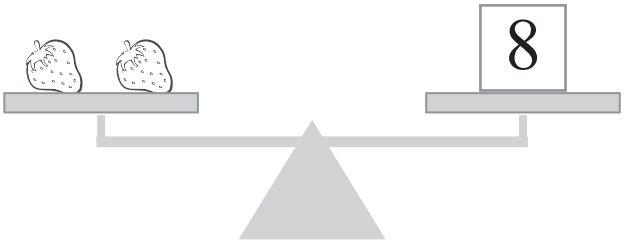

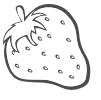 = 4

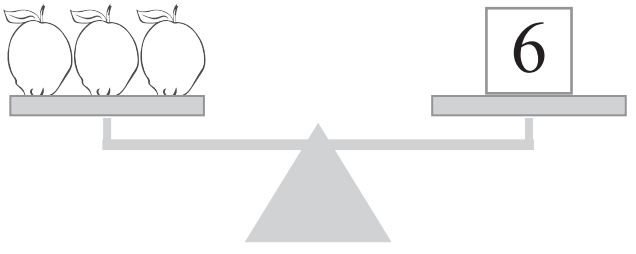

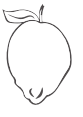 = 2

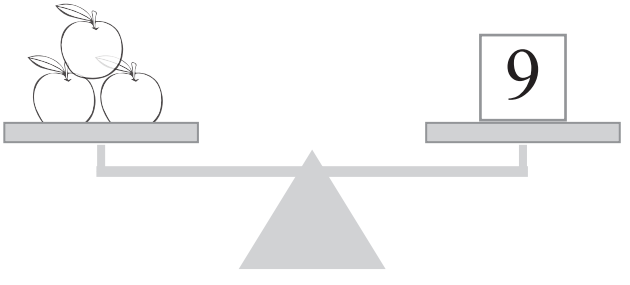

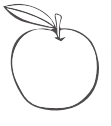 = 3

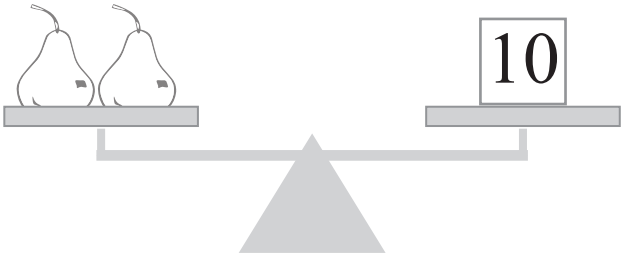

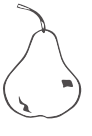 = 5