Measuring weight

What is the mass of the objects?

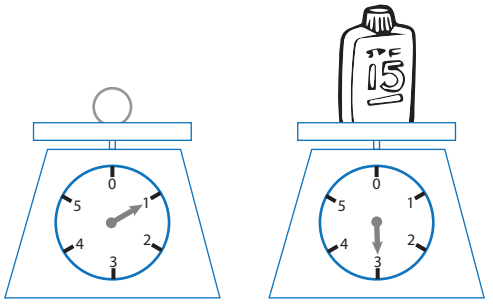

The bottle is ___ ◯ heavy

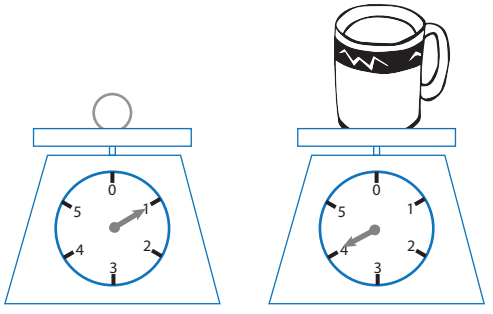

The mug is ___ ◯ heavy

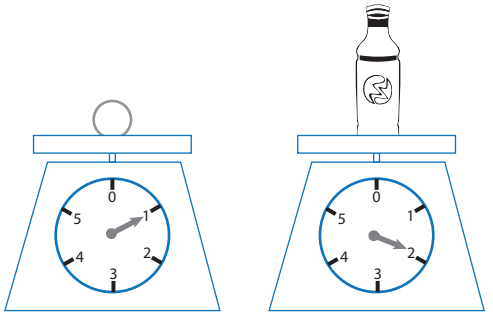

The bottle is ___ ◯ heavy

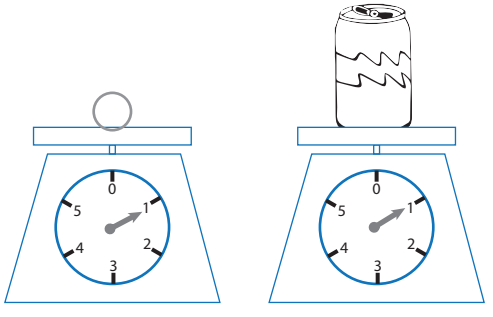

The can is ___ ◯ heavy

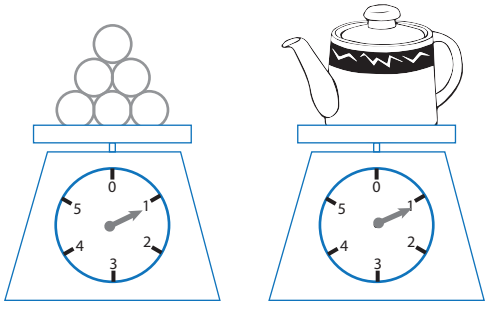

The teapot is ___ ◯ heavy

Measuring weight

What is the mass of the objects?

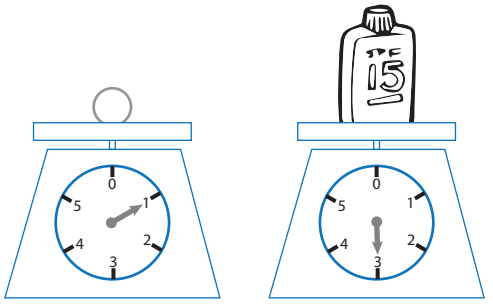

The bottle is 3 heavy

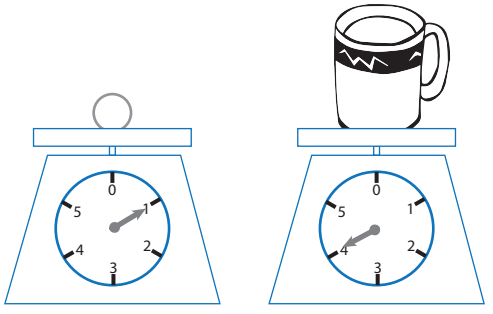

The mug is 4 heavy

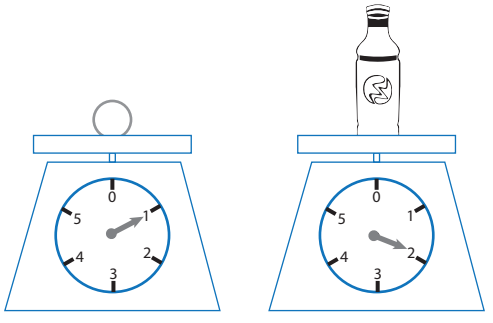

The bottle is 2 heavy

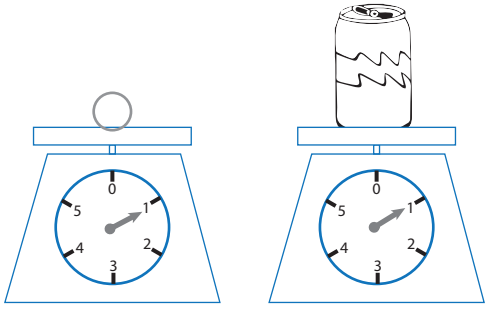

The can is 1 heavy

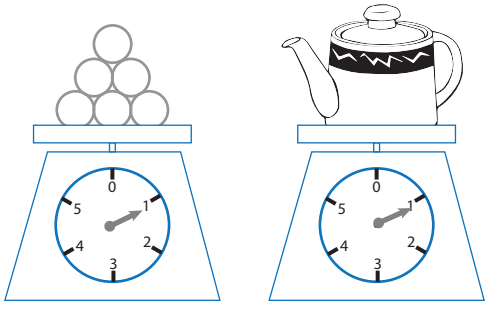

The teapot is 6 heavy