Division Groups

Name: _____ Class: _____

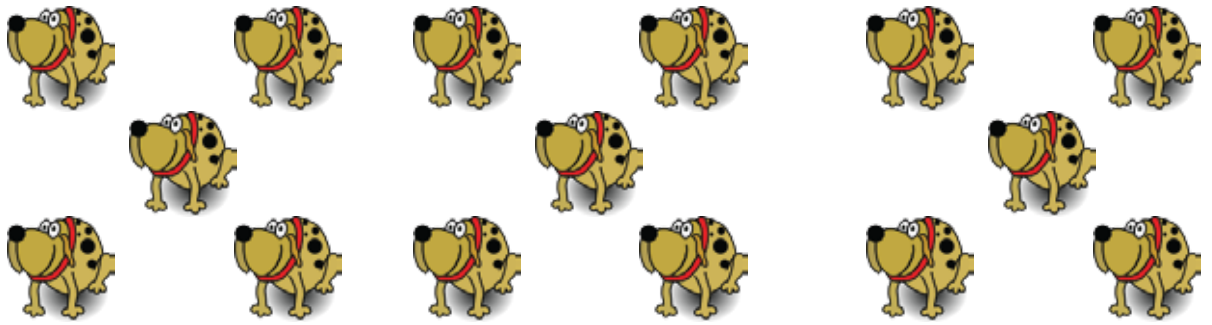

Look at the pictures and answer the questions

1. How many dogs are there altogether?

2. How many groups of 3 can you make out of this?

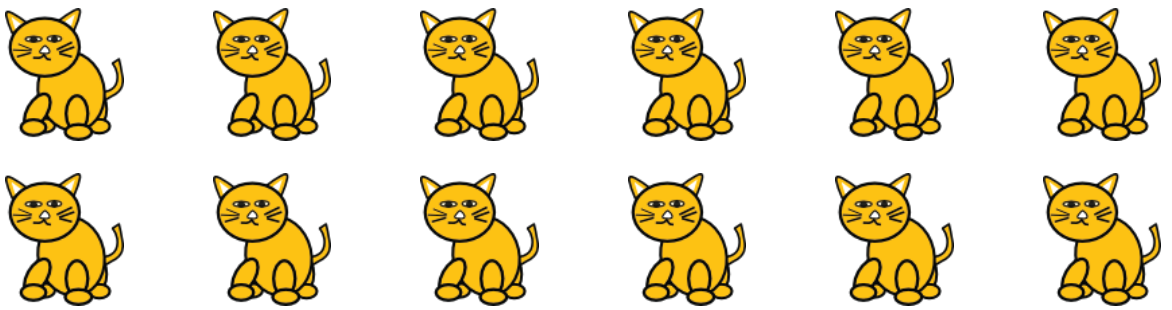

3. How many cats are there altogether?

4. How many groups of 3 can you make out of this?

5. How many groups of 6 can you make out of this?

copyright: www.mathinenglish.com

Answers

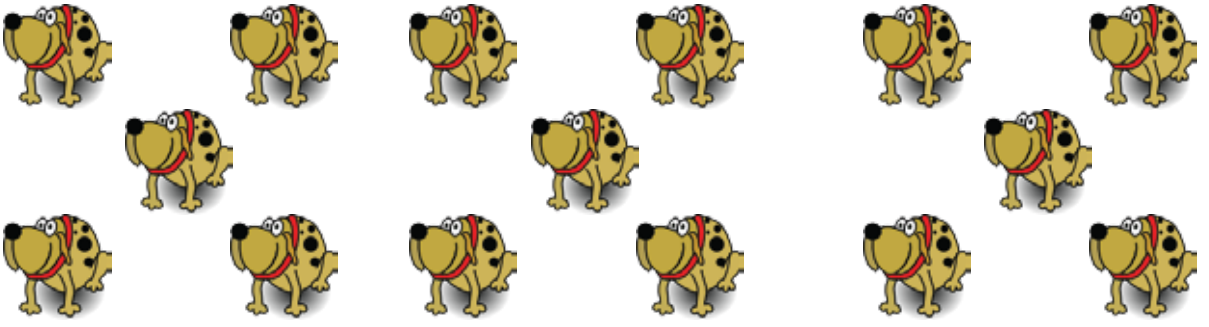

Look at the pictures and answer the questions

1. How many dogs are there altogether?

   15 dogs

2. How many groups of 3 can you make out of this?

   5 groups

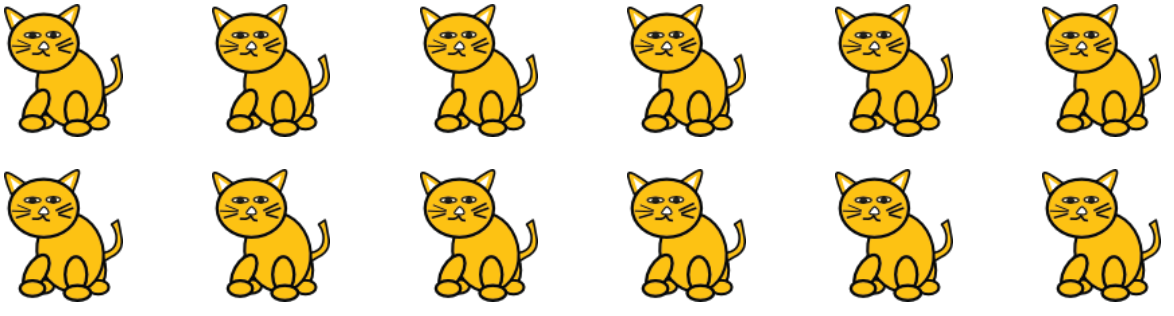

3. How many cats are there altogether?

   12 cats

4. How many groups of 3 can you make out of this?

   4 groups

5. How many groups of 6 can you make out of this?

   2 groups

copyright: www.mathinenglish.com