Coming to school

Name: _____ Score: _____

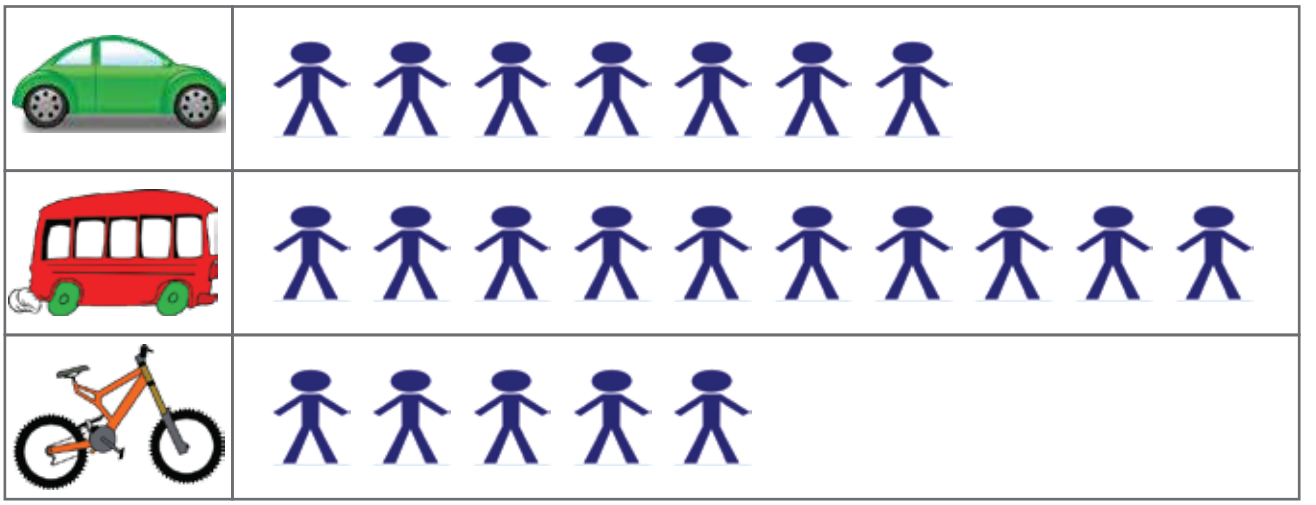

A teacher asked all students in his class how they come to school in the morning. He made the following picture graph of his findings. Use it to answer the questions.

Each 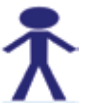 stand for 1 student

1) How many come to school by bus?

2) How many come to school by bicycle?

3) How many more students come by car than by bicycle?

4) How many more students come by bus than by car?

5) How many students do not come by bus to school?

6) How many students are in this class?

copyright: www.mathinenglish.com

Answers

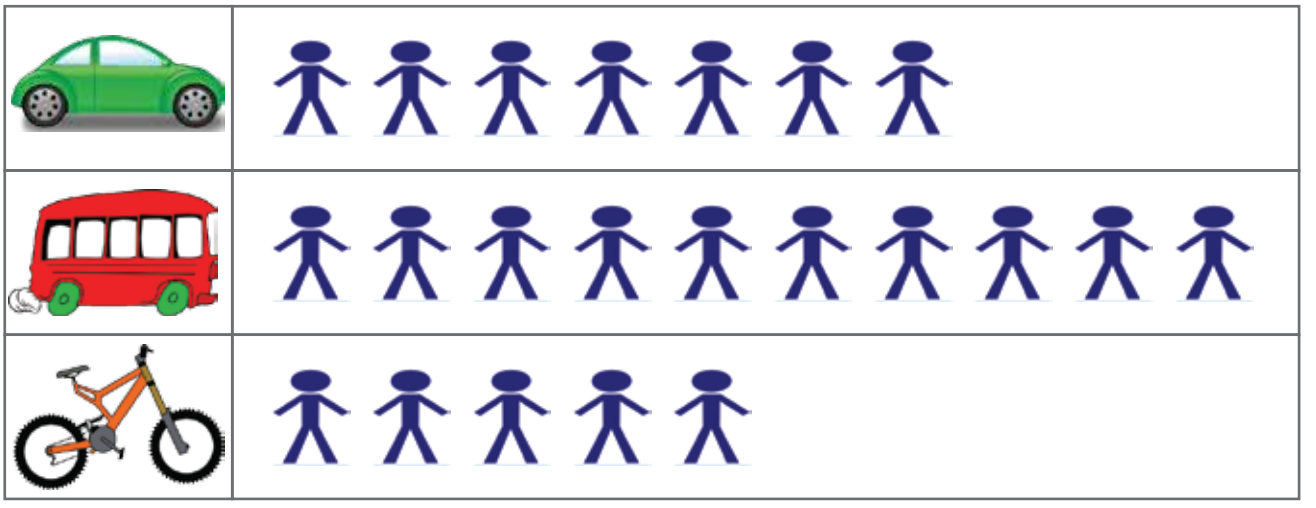

A teacher asked all students in his class how they come to school in the morning. He made the following picture graph of his findings. Use it to answer the questions.

Each 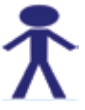 stand for 1 student

1) How many come to school by bus?

   10 students

2) How many come to school by bicycle?

   5 students

3) How many more students come by car than by bicycle?

   2 students

4) How many more students come by bus than by car?

   3 students

5) How many students do not come by bus to school?

   12 students

6) How many students are in this class?

   22 students

copyright: www.mathinenglish.com