Lunch Snacks

Name: _____ Score: _____

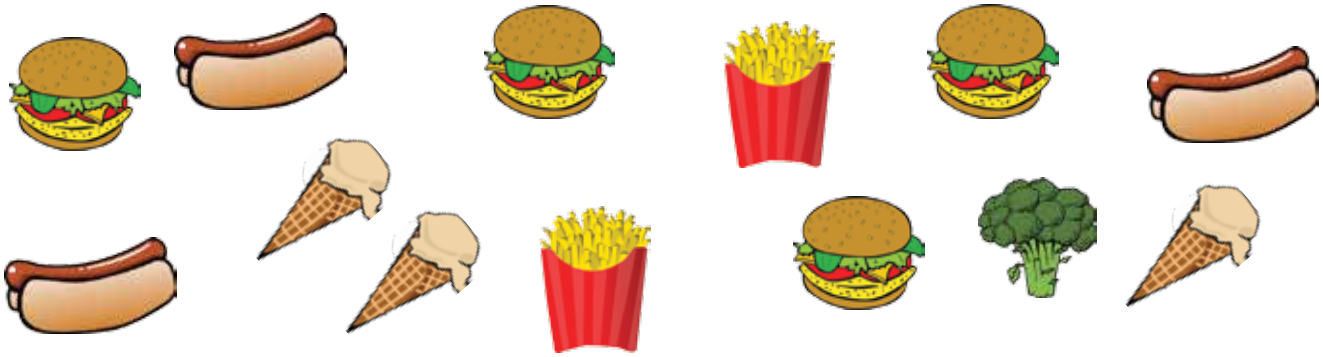

The teacher asked the students about their favorite luch snack. The following pictures show which snack each student liked the most. Use the information to answer the questions.

1) Count the snacks and complete the graph. Use a 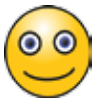 for 1 lunch snack.

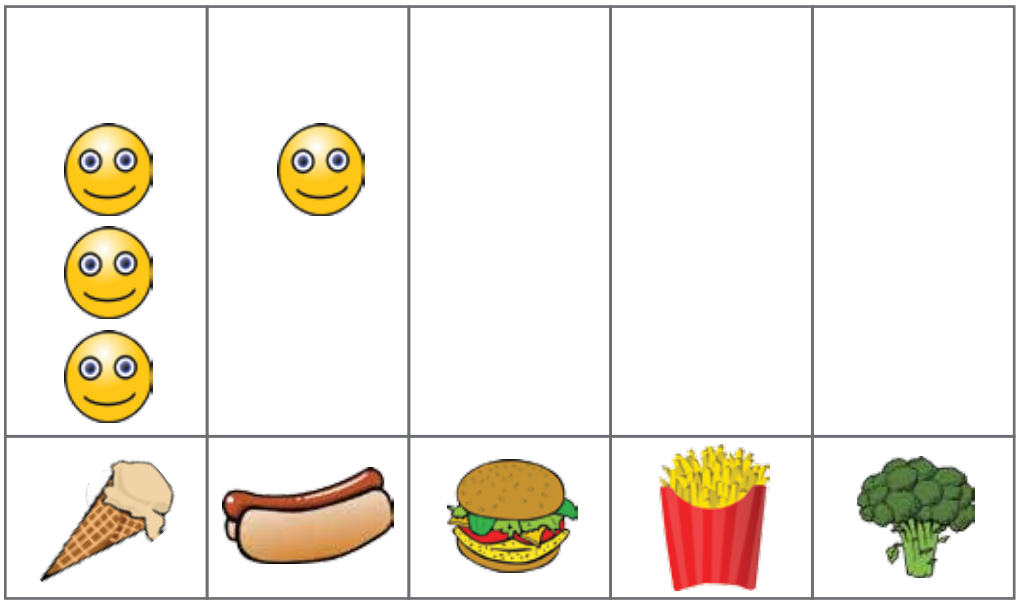

2) Which lunch snack was the most favorite ?

3) How many students liked the brocolli or the French fries the most?

4) How many students did not choose ice-cream as their favorite snack?

5) How many students were asked about their favorite snack altogether?

copyright: www.mathinenglish.com

Answers

The teacher asked the students about their favorite luch snack. The following pictures show which snack each student liked the most. Use the information to answer the questions.

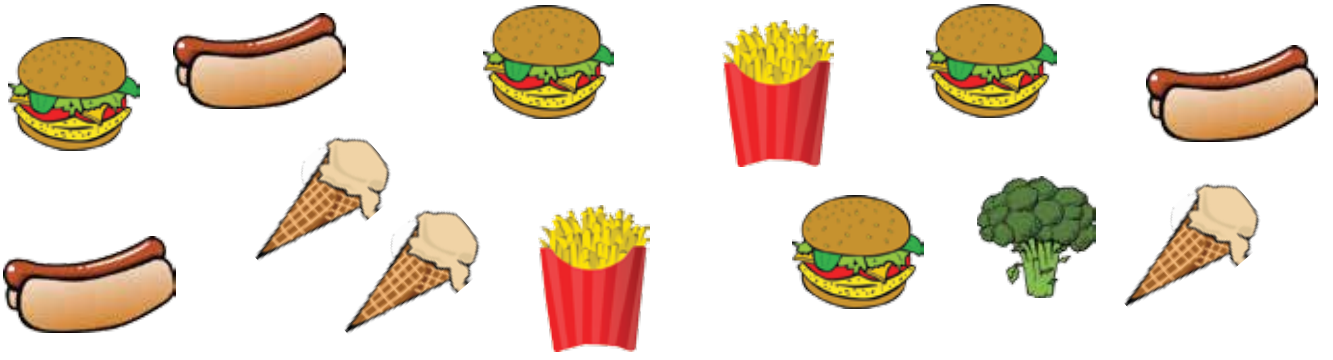

1) Count the snacks and complete the graph. Use a 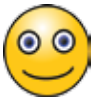 for 1 lunch snack.

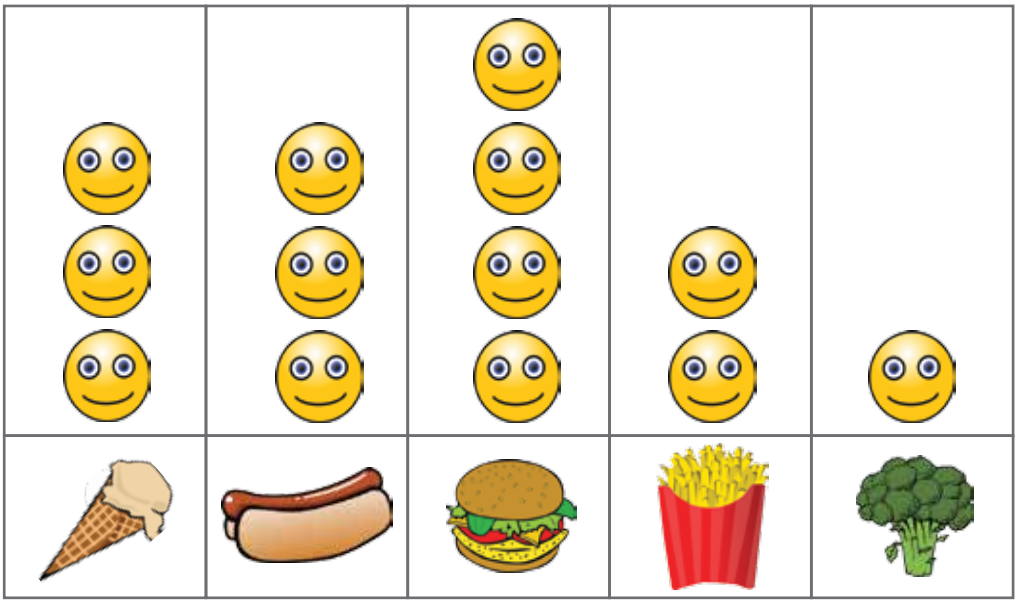

2) Which lunch snack was the most favorite ?

The hamburger

3) How many students liked the brocolli or the French fries the most?

3 students

4) How many students did not choose ice-cream as their favorite snack?

10 students

5) How many students were asked about their favorite snack altogether?

13 students

copyright: www.mathinenglish.com