Shape Algebra Boxes

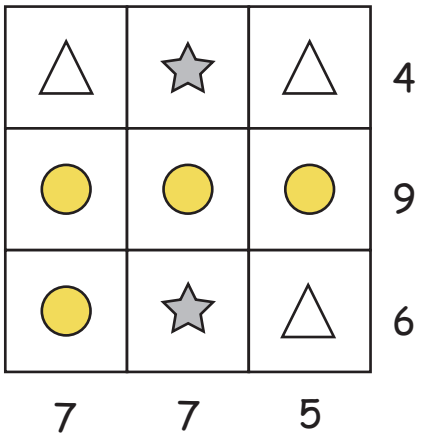

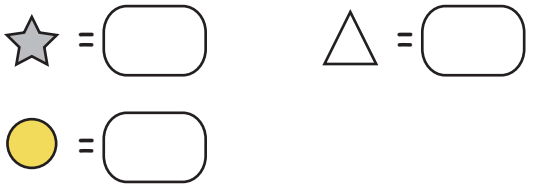

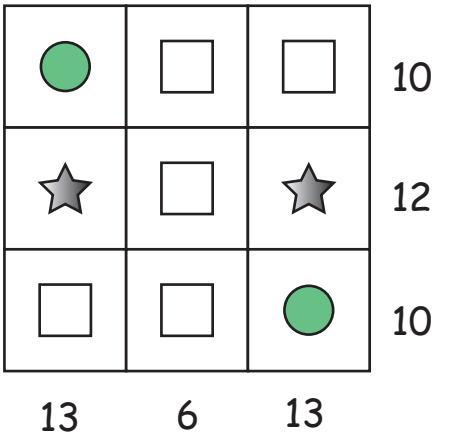

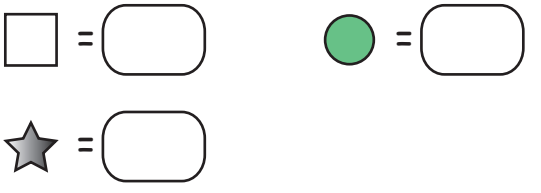

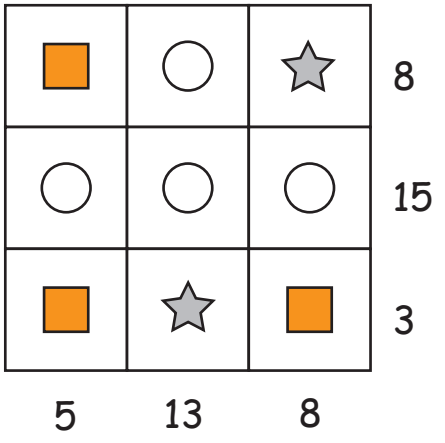

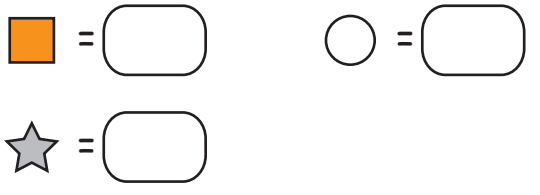

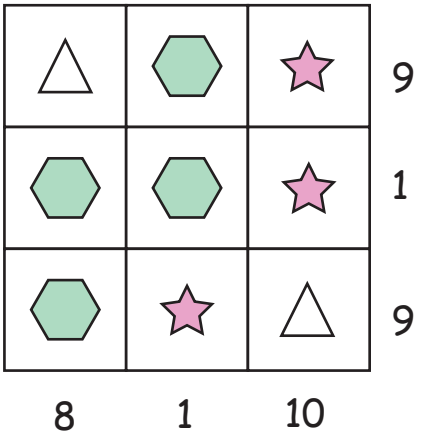

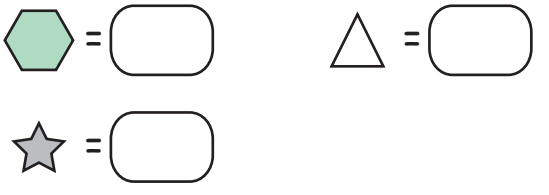

Given the sums of each row and column, find the value of the shapes.

copyright: www.mathinenglish.com

Answers

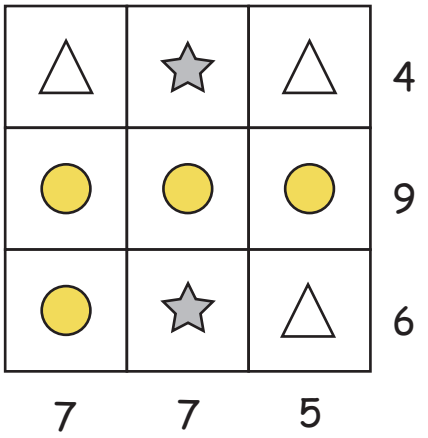

Given the sums of each row and column, find the value of the shapes.

☆ = 2 △ = 1

● = 3

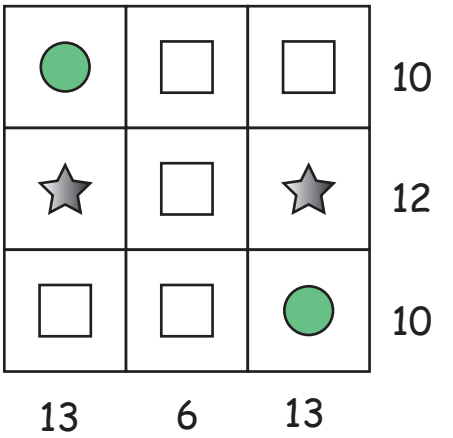

□ = 2 ● = 6

★ = 5

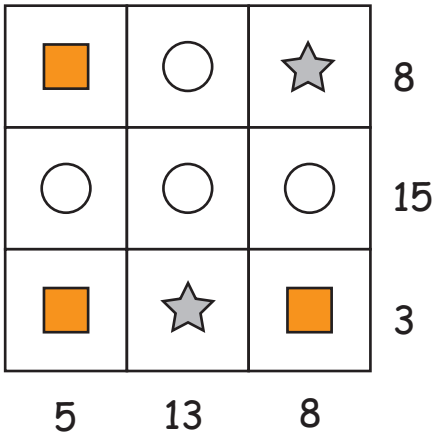

■ = 0 ○ = 5

☆ = 3

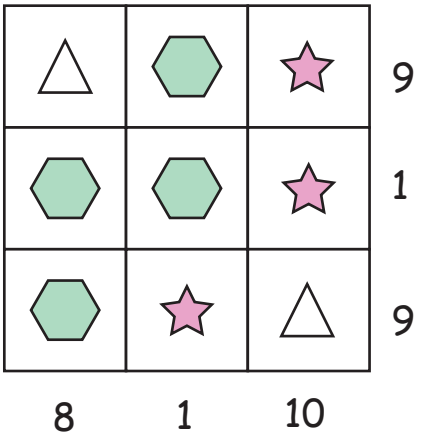

⬢ = 0 △ = 8

☆ = 1

copyright: www.mathinenglish.com