Area of a Regular Polygons

Name: _____ Class: _____

Find the area of the following regular polygons (not to scale). Use the formula: **area = 1/2 x (apothem x perimeter).** The apothem was rounded off.

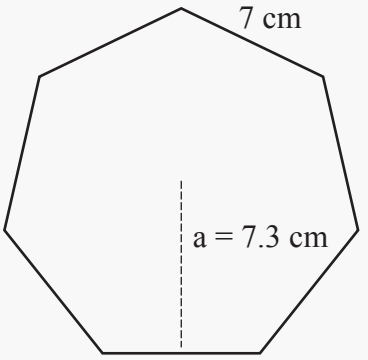

Area: _____

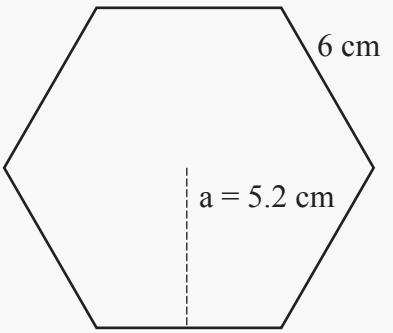

Area: _____

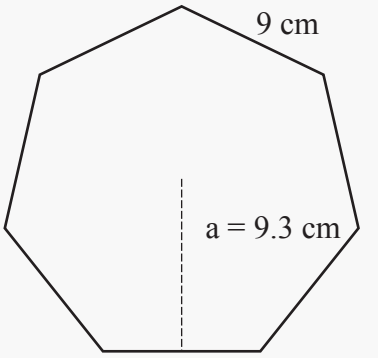

Area: _____

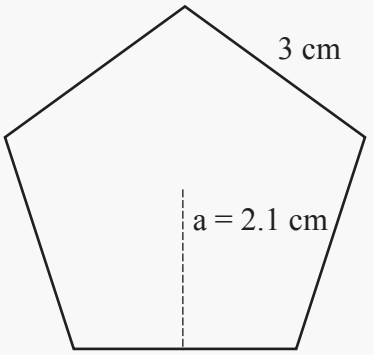

Area: _____

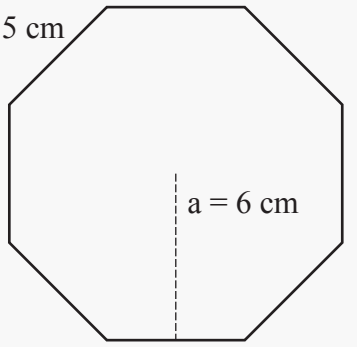

Area: _____

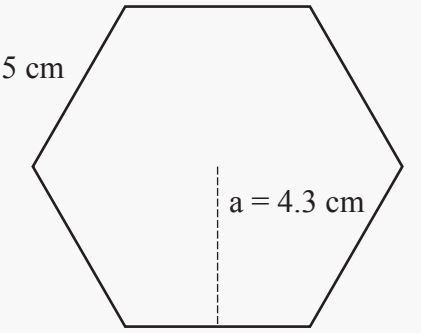

Area: _____

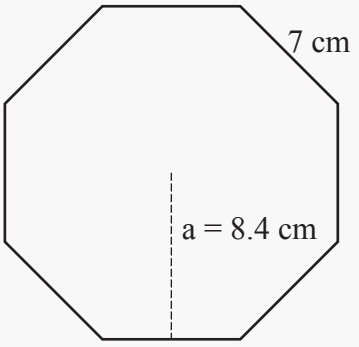

Area: _____

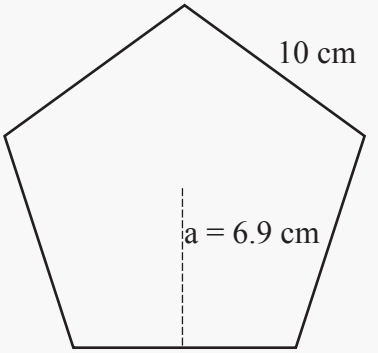

Area: _____

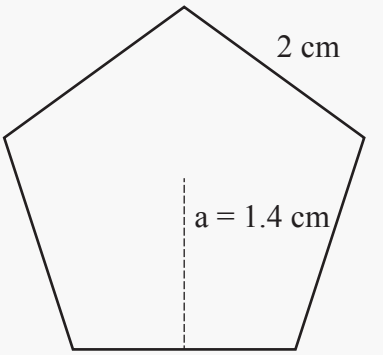

Area: _____

copyright: www.mathinenglish.com

Answers

Find the area of the following regular polygons (not to scale). Use the formula: **area = 1/2 x (apothem x perimeter).** The apothem was rounded off.

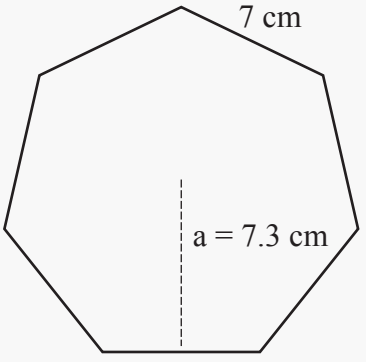

Area: 178.85 cm^2

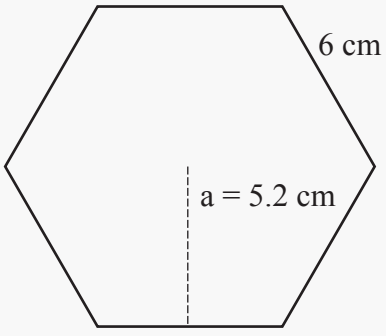

Area: 93.6 cm^2

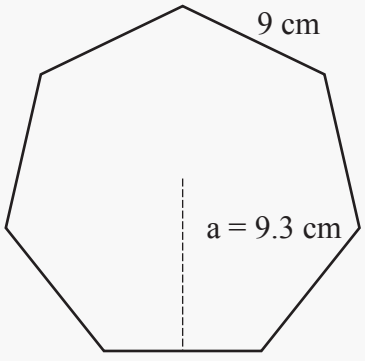

Area: 292.95 cm^2

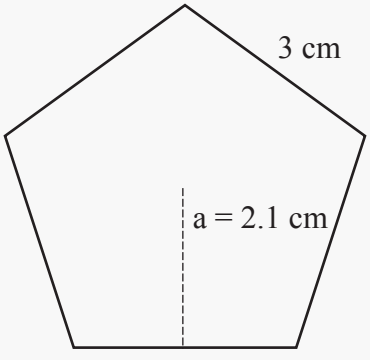

Area: 15.75 cm^2

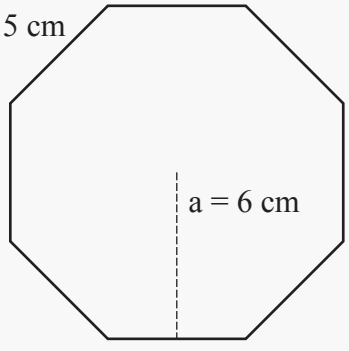

Area: 120 cm^2

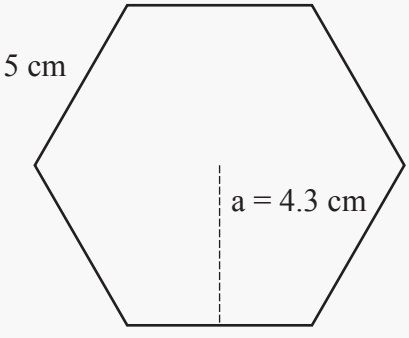

Area: 64.5 cm^2

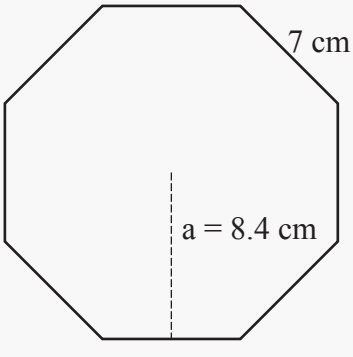

Area: 235.2 cm^2

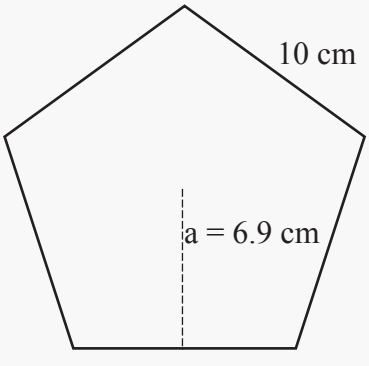

Area: 172.5 cm^2

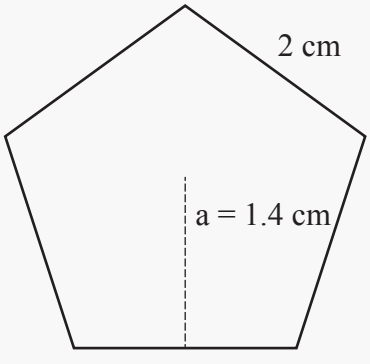

Area: 7 cm^2

copyright: www.mathinenglish.com