Draw the Pointer

Name: _____ Class: _____

Draw the pointer on each of the following weighing scales.

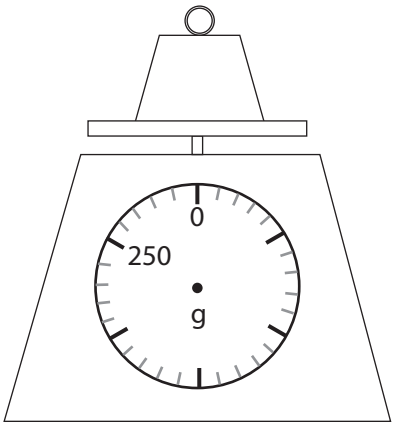

190 grams

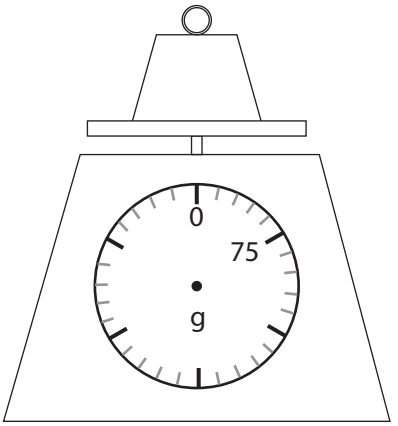

180 grams

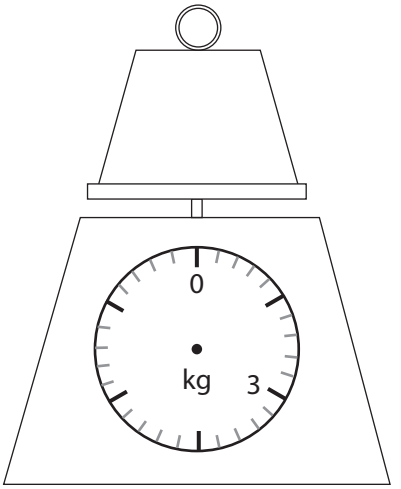

4,200 grams

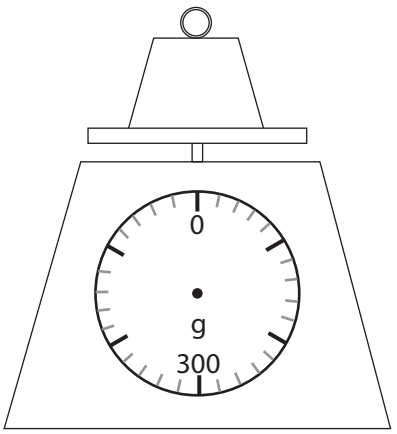

400 grams

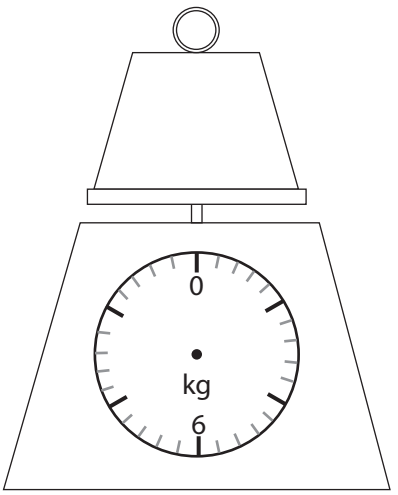

4,400 grams

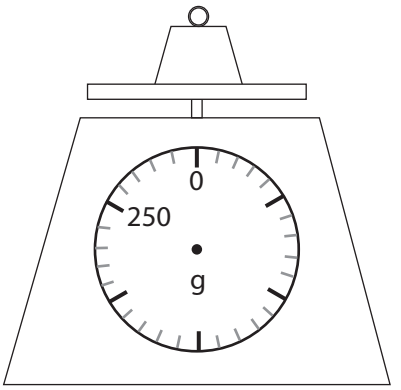

90 grams

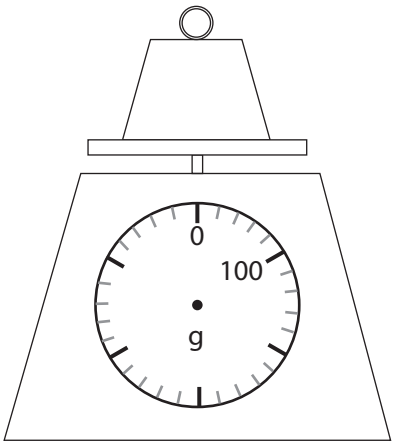

480 grams

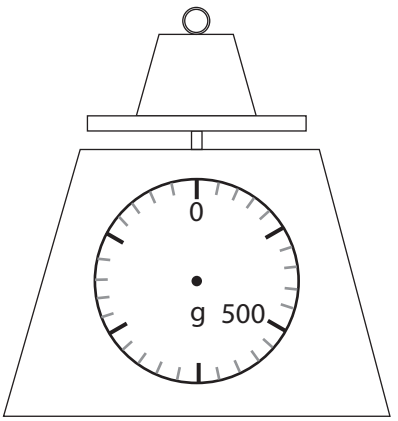

250 grams

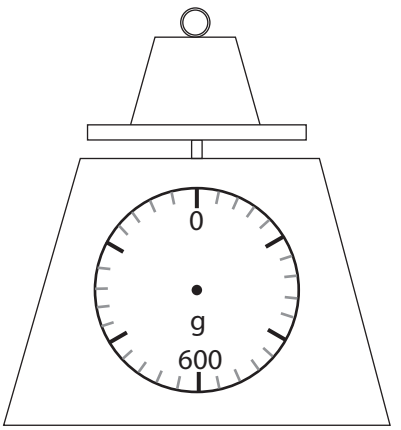

240 grams

copyright: www.mathinenglish.com

Answers

Draw the pointer on each of the following weighing scales.

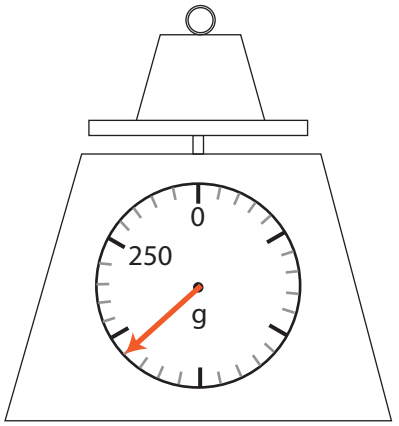

190 grams

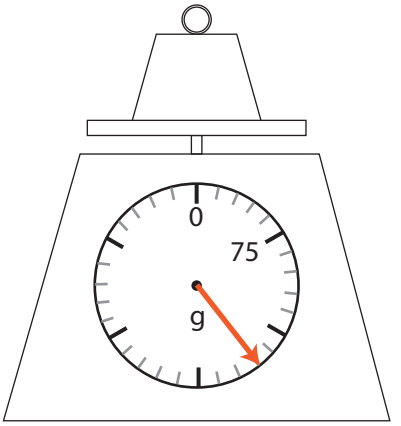

180 grams

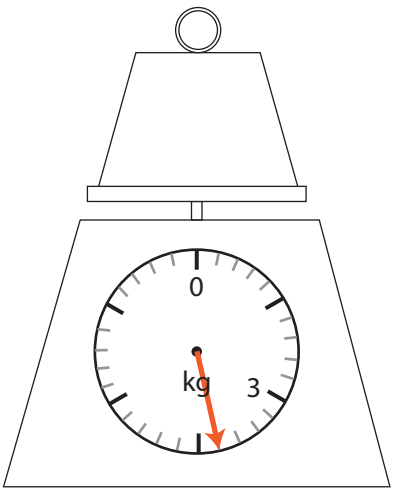

4,200 grams

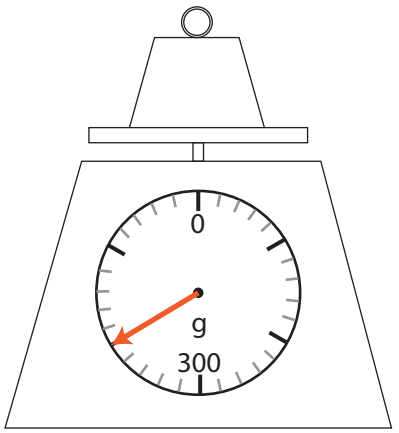

400 grams

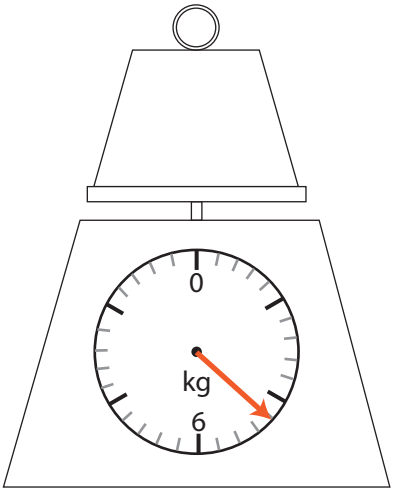

4,400 grams

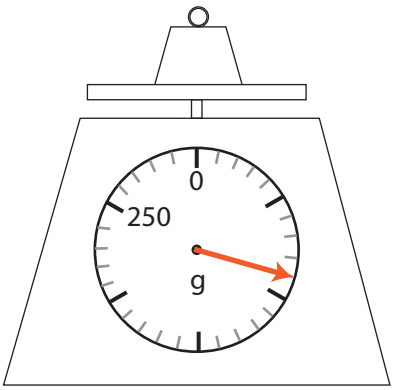

90 grams

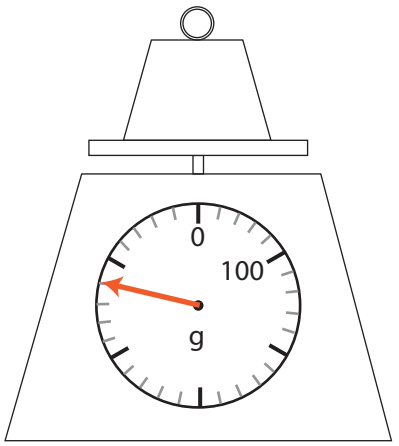

480 grams

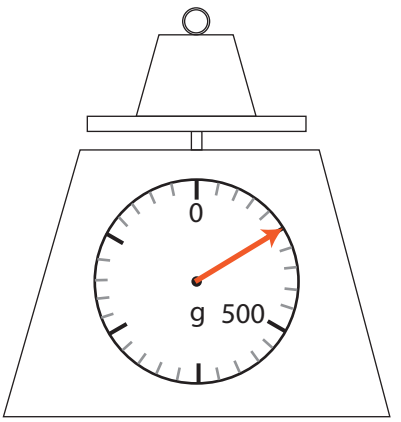

250 grams

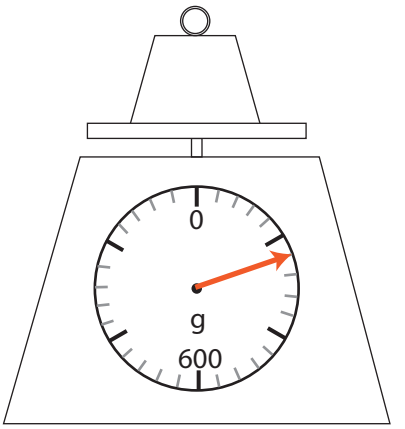

240 grams

copyright: www.mathinenglish.com