Minute and Hour Hands

Name: _____ Class: _____

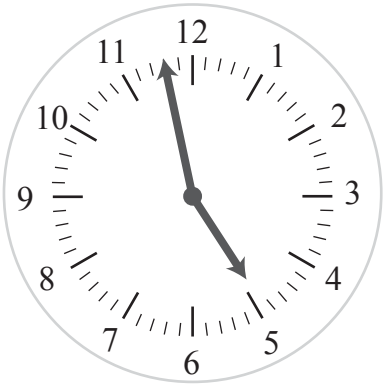

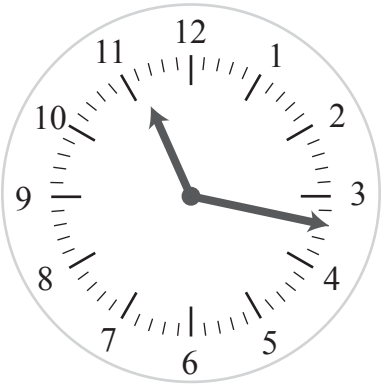

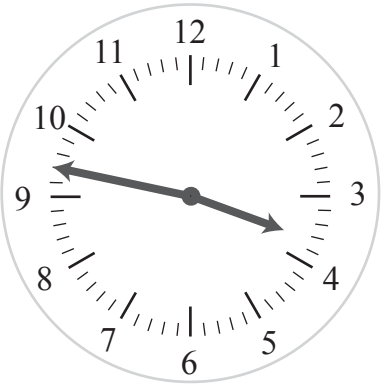

Read the clocks and tell the time to the nearest minute.

04 : 58

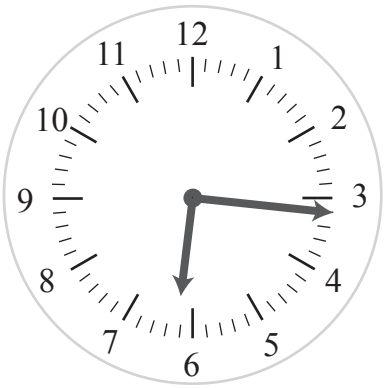

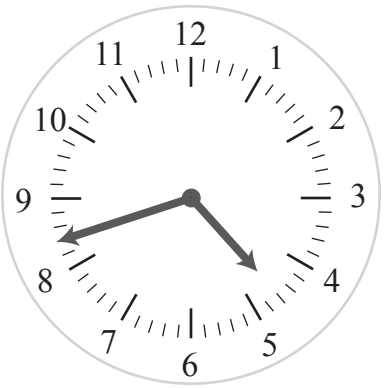

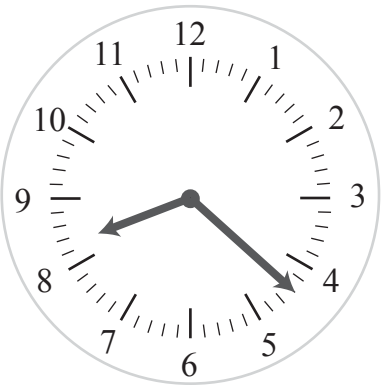

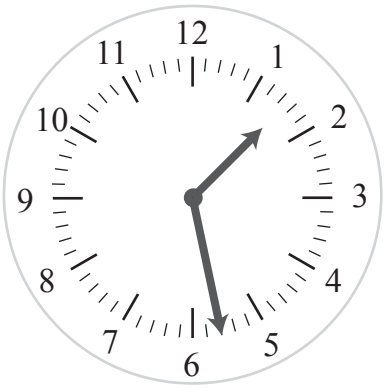

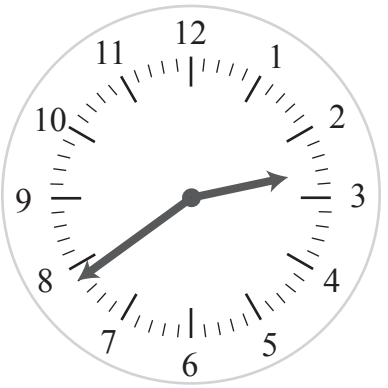

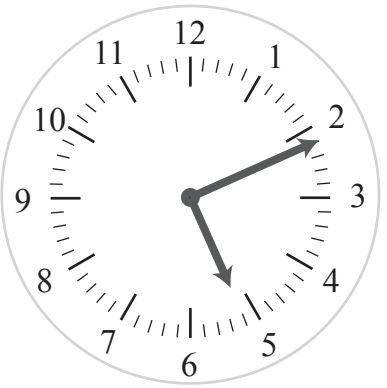

copyright: www.mathinenglish.com

Answers

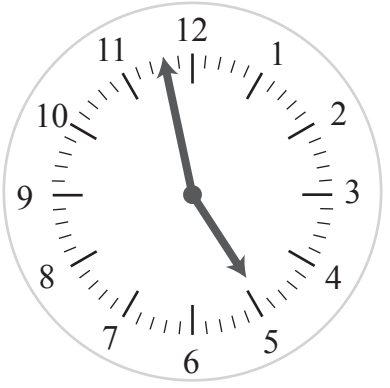

Read the clocks and tell the time to the nearest minute.

04 : 58

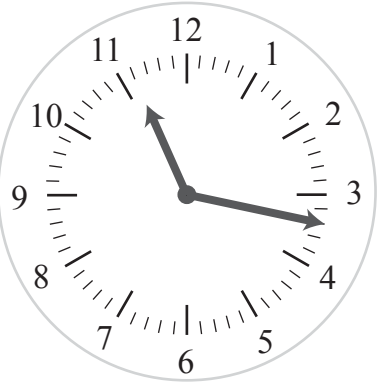

11 : 17

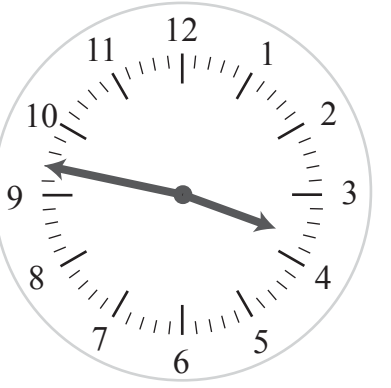

03 : 47

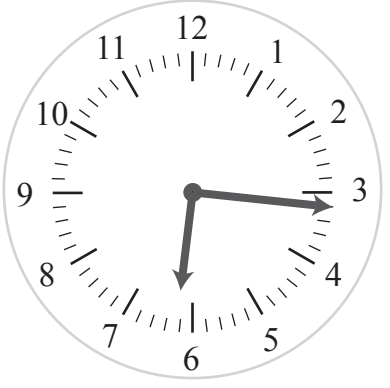

06 : 16

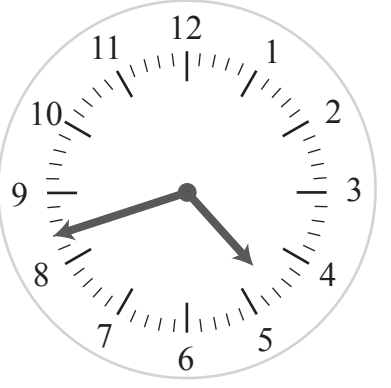

04 : 42

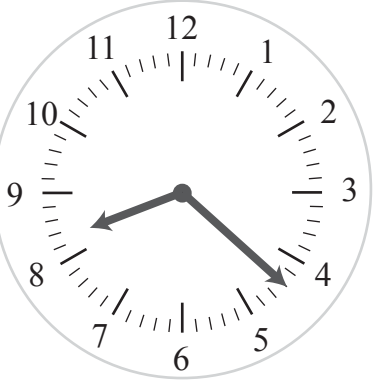

08 : 22

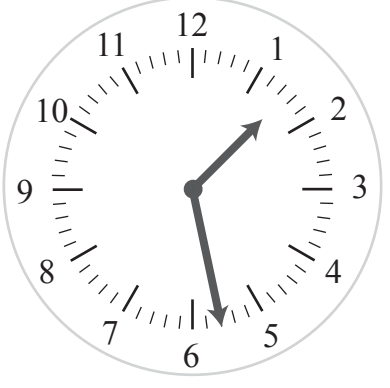

01 : 28

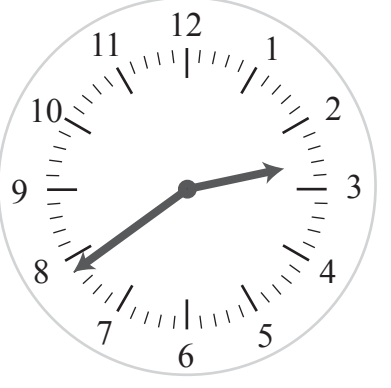

02 : 39

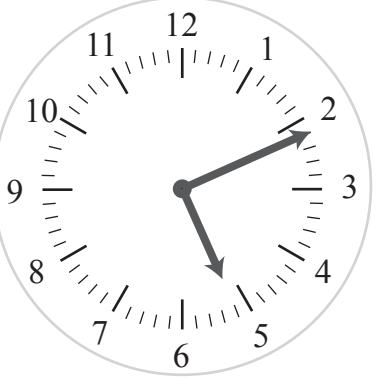

05 : 11

copyright: www.mathinenglish.com