Compound Shapes

Name: _____ Class: _____

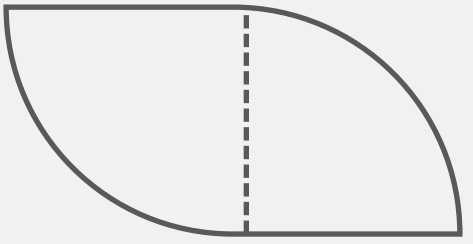

Name the basic shapes that make up the following objects (you might need a ruler!)

This shape is made up of _____

_____

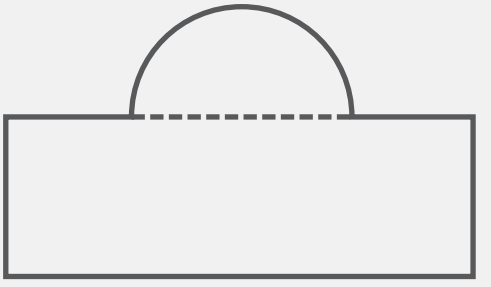

This shape is made up of _____

and _____

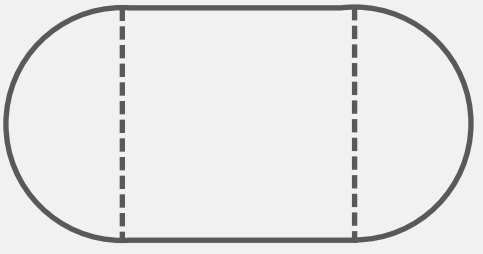

This shape is made up of _____

and _____

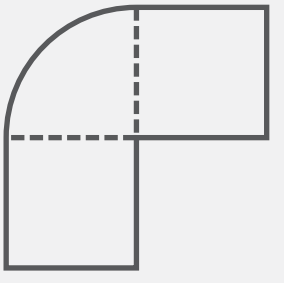

This shape is made up of _____

and _____

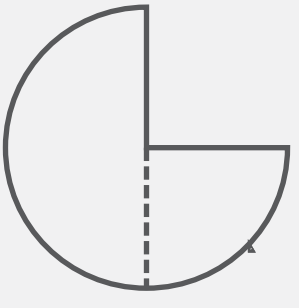

This shape is made up of _____

and _____

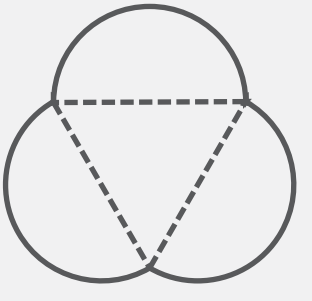

This shape is made up of _____

and _____

copyright: www.mathinenglish.com

Answers

Name the basic shapes that make up the following objects (you might need a ruler!)

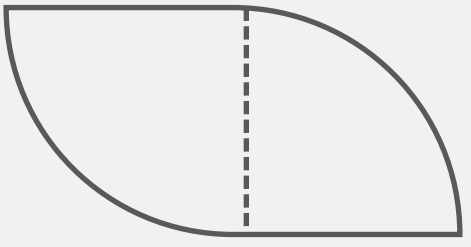

This shape is made up of 2 quarter circles.

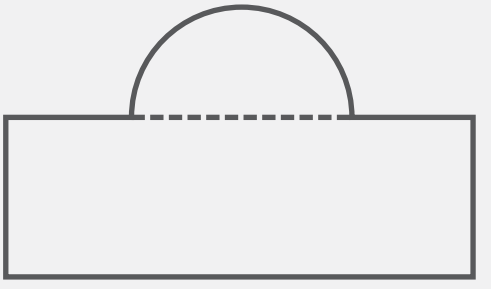

This shape is made up of a rectangle and a semi circle

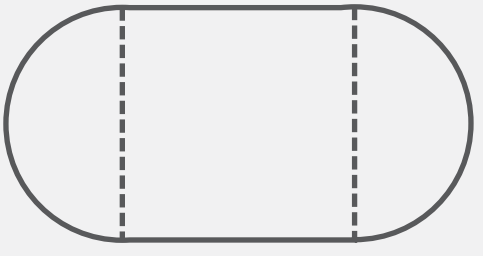

This shape is made up of a square and 2 semi circles

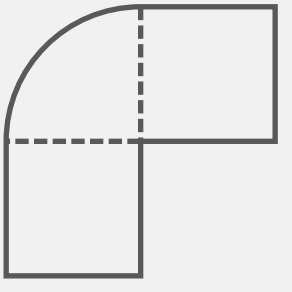

This shape is made up of 2 squares and a quarter circle

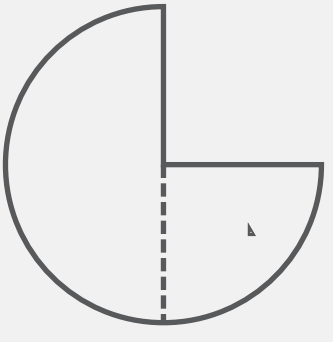

This shape is made up of a semi circle and a quarter circle

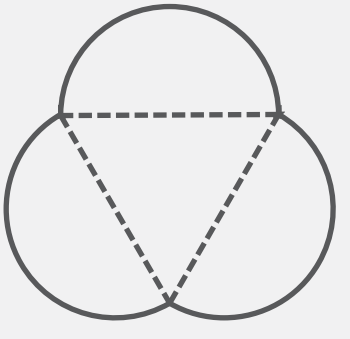

This shape is made up of a triangle and 3 quarter circles

copyright: www.mathinenglish.com