Shaded and Not Shaded

Name: _____ Score: _____

What fractions of the following shapes are shaded and not shaded.

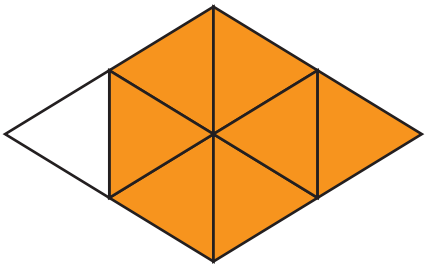

shaded ☐ not shaded ☐

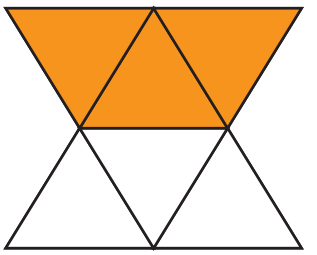

shaded ☐ not shaded ☐

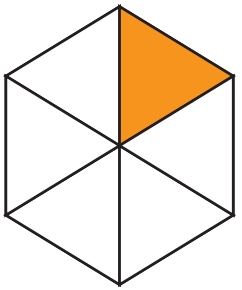

shaded ☐ not shaded ☐

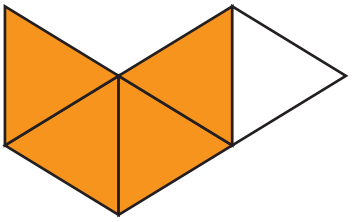

shaded ☐ not shaded ☐

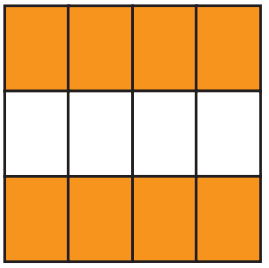

shaded ☐ not shaded ☐

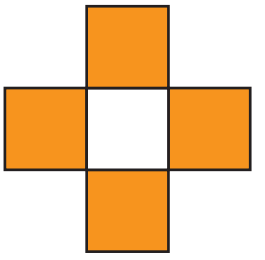

shaded ☐ not shaded ☐

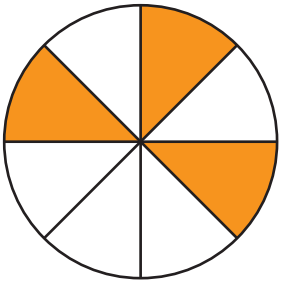

shaded ☐ not shaded ☐

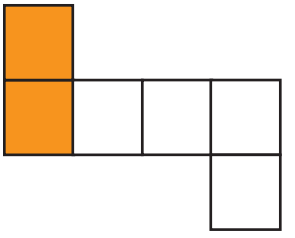

shaded ☐ not shaded ☐

copyright: www.mathinenglish.com

Answers

What fractions of the following shapes are shaded and not shaded.

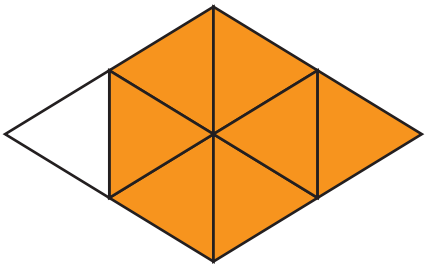

shaded $\frac{7}{8}$ not shaded $\frac{1}{8}$

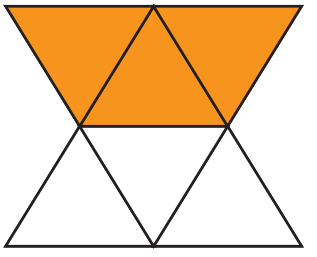

shaded $\frac{3}{6}$ not shaded $\frac{3}{6}$

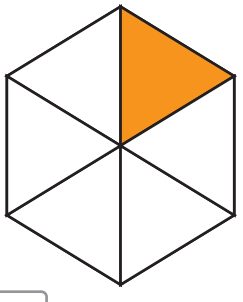

shaded $\frac{1}{6}$ not shaded $\frac{5}{6}$

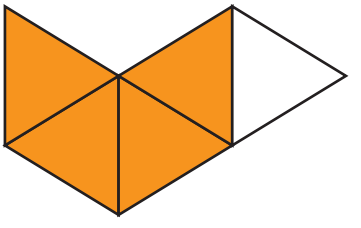

shaded $\frac{4}{5}$ not shaded $\frac{1}{5}$

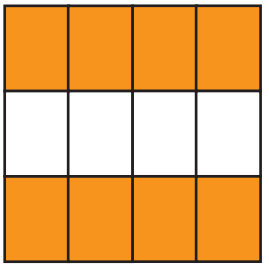

shaded $\frac{8}{12}$ not shaded $\frac{4}{12}$

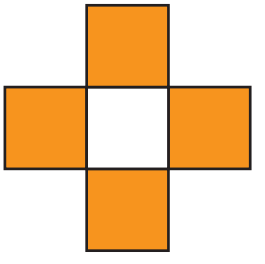

shaded $\frac{4}{5}$ not shaded $\frac{1}{5}$

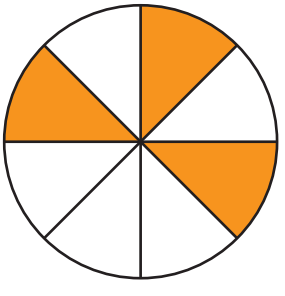

shaded $\frac{3}{8}$ not shaded $\frac{5}{8}$

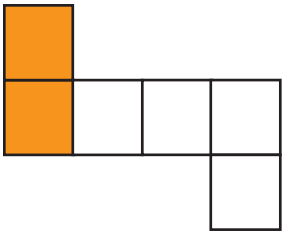

shaded $\frac{2}{6}$ not shaded $\frac{4}{6}$

copyright: www.mathinenglish.com