Compound shapes

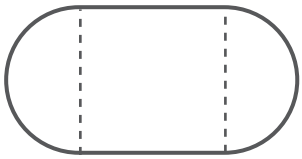

Name the shapes that make up these compound shapes.
If you are not sure, use your ruler.

1 square

2 semicircles

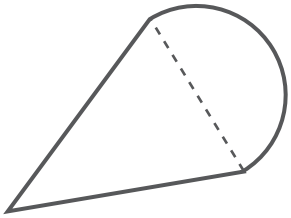

1 _____

1 _____

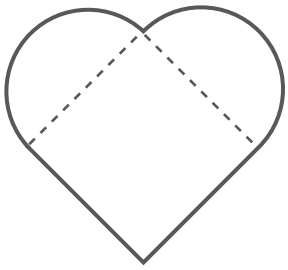

1 _____

2 _____

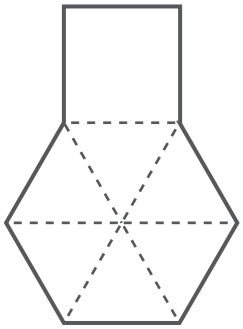

1 _____

6 _____

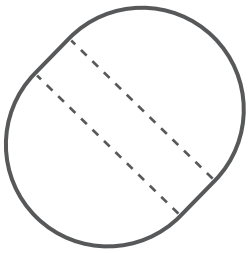

1 _____

2 _____

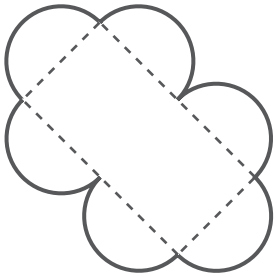

1 _____

6 _____

Compound shapes

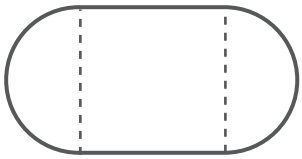

Name the shapes that make up these compound shapes.
If you are not sure, use your ruler.

1 square

2 semicircles

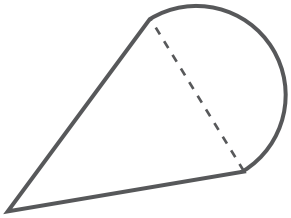

1 triangle

1 semicircle

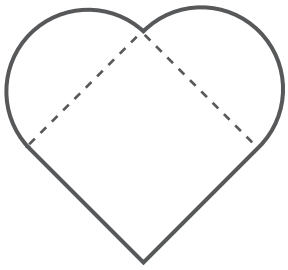

1 square

2 semicircles

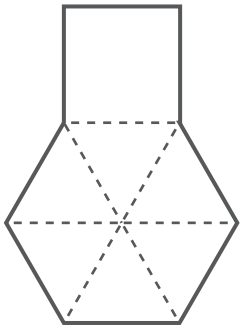

1 square

6 triangles

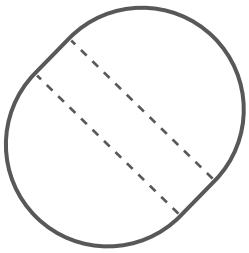

1 rectangle

2 semicircles

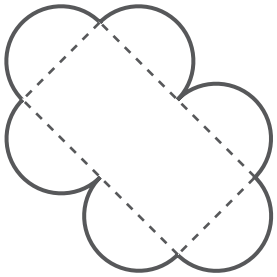

1 rectangle

6 semicircles