Telling time to the nearest 15 minutes

Write the time. Use the words quarter and half.

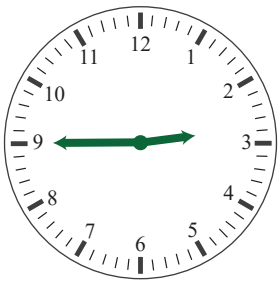

a quarter to 3

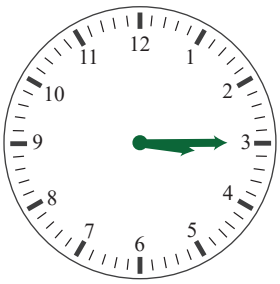

a quarter past 3

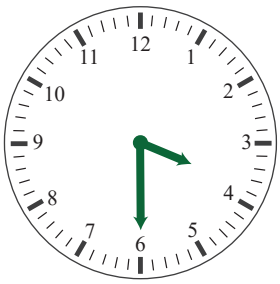

half past 3

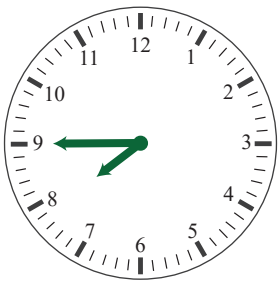

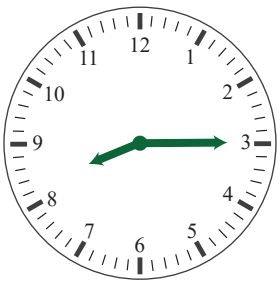

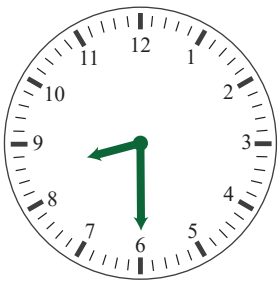

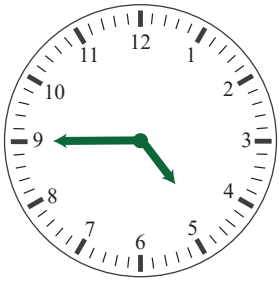

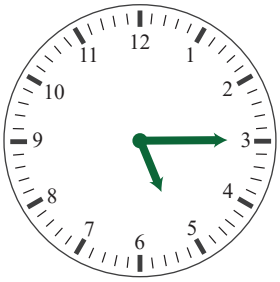

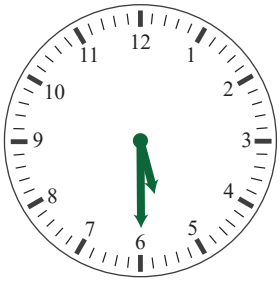

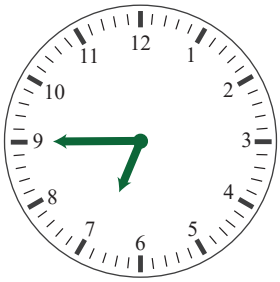

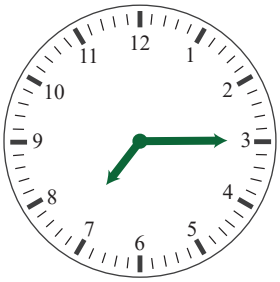

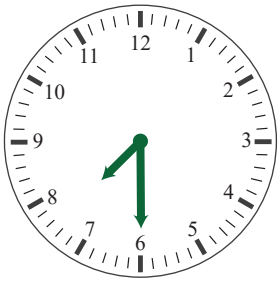

Telling time to the nearest 15 minutes

Write the time. Use the words quarter and half.

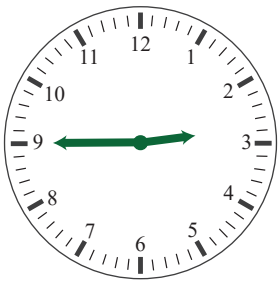

a quarter to 3

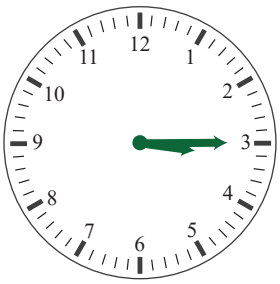

a quarter past 3

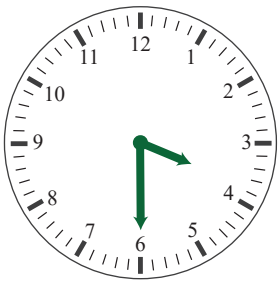

half past 3

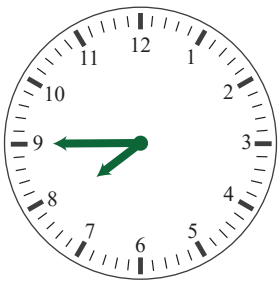

a quarter to 8

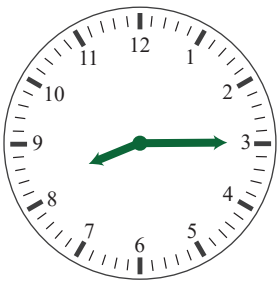

a quarter past 8

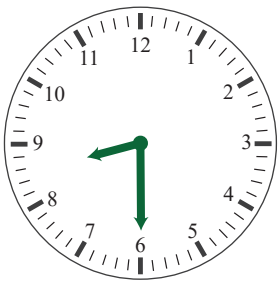

half past 8

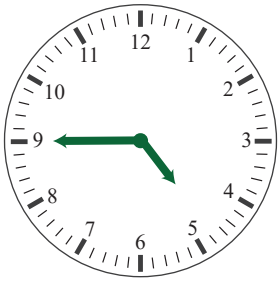

a quarter to 5

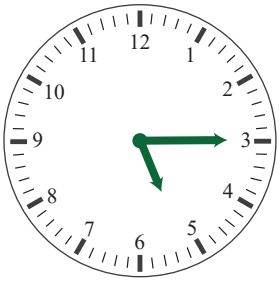

a quarter past 5

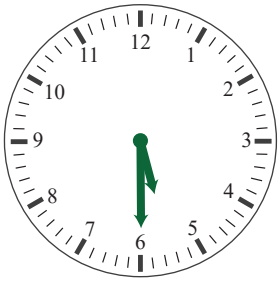

half past 5

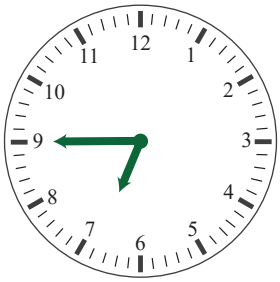

a quarter to 7

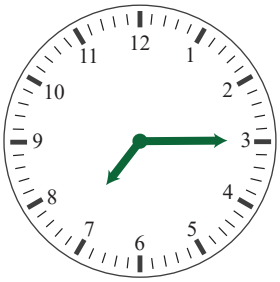

a quarter past 7

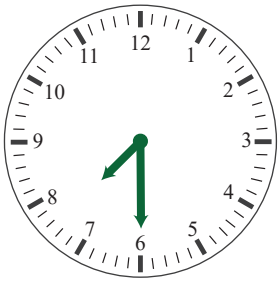

half past 7