Telling time to the nearest 15 minutes

Write the time. Use 'half past' , '15 to' and '15 past'

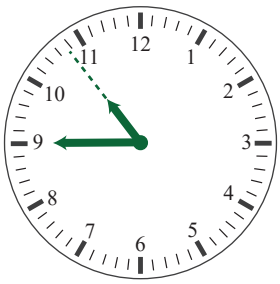

15 to 11

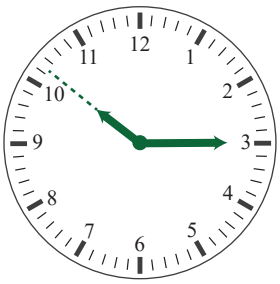

15 past 10

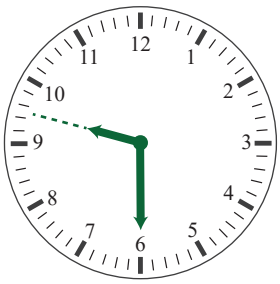

half past 9

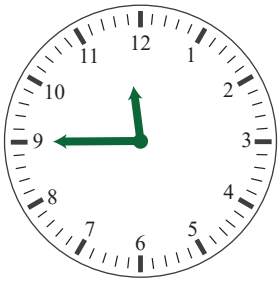

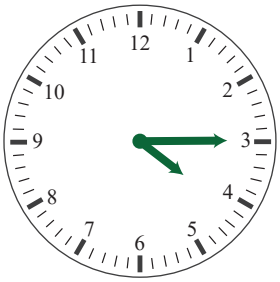

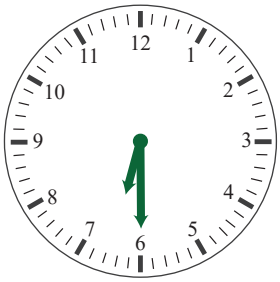

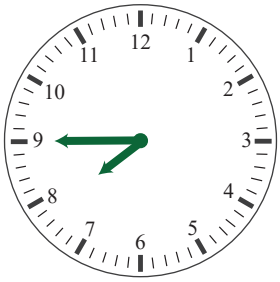

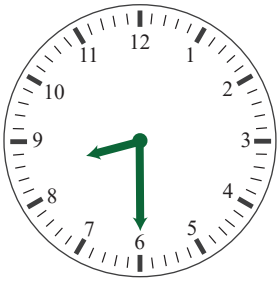

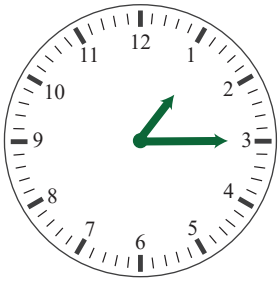

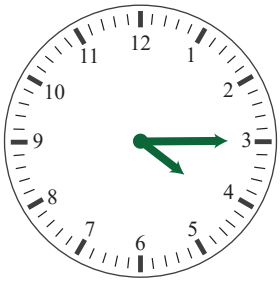

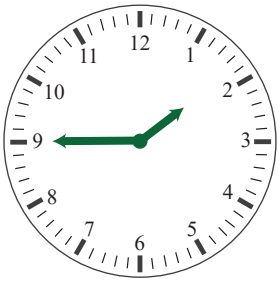

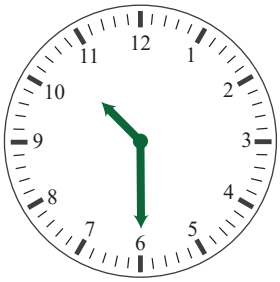

Telling time to the nearest 15 minutes

Write the time. Use 'half past' , '15 to' and '15 past'

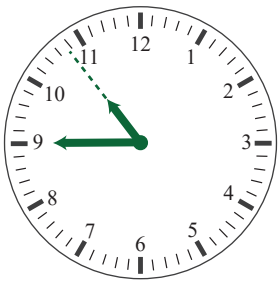

15 to 11

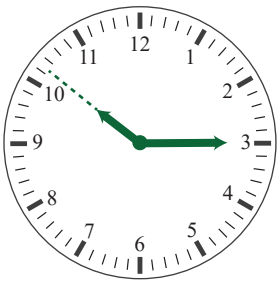

15 past 10

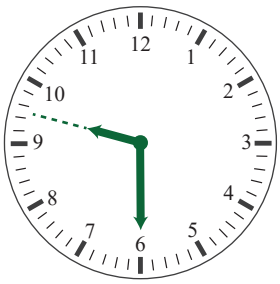

half past 9

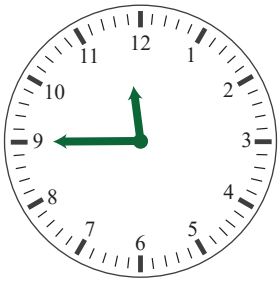

15 to 12

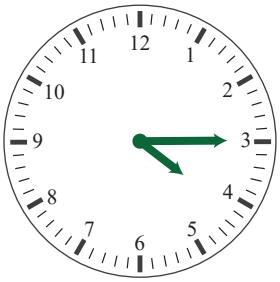

15 past 4

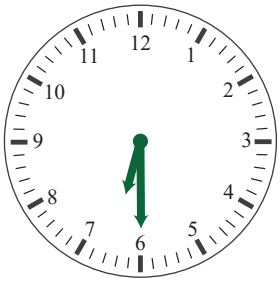

half past 6

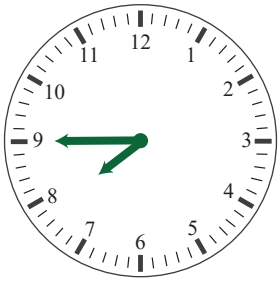

15 to 8

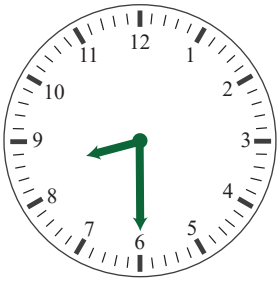

half past 8

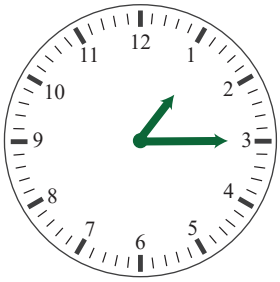

15 past 1

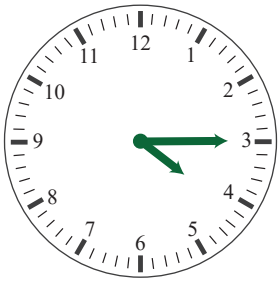

15 past 4

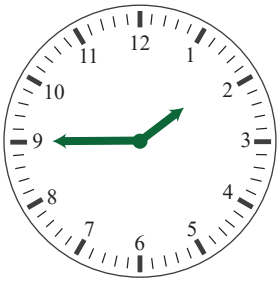

15 to 2

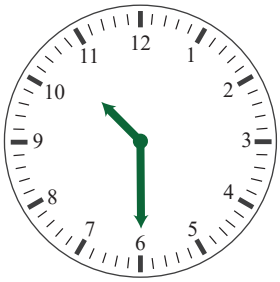

half past 10