Counting up to 50

Draw the correct number of counters in each set

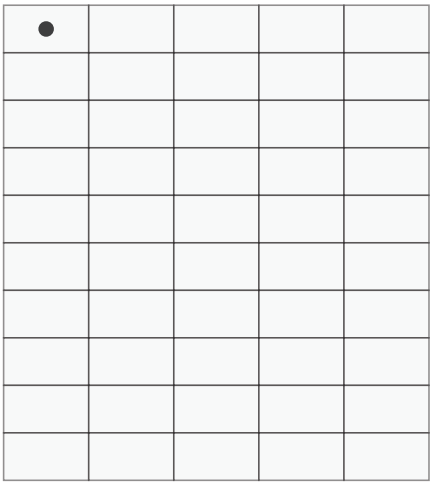

25

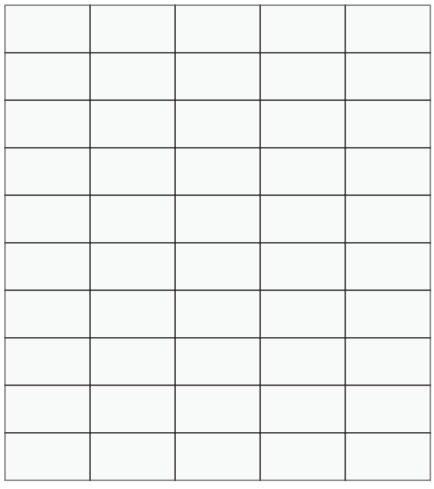

30

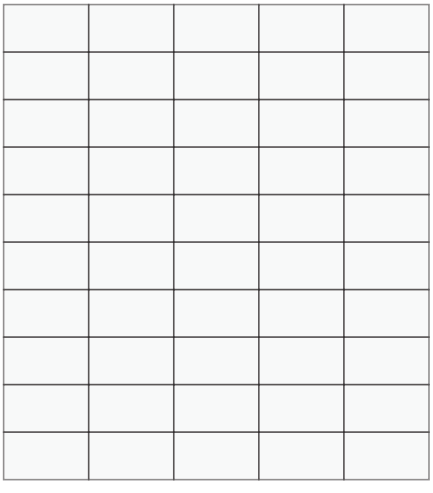

39

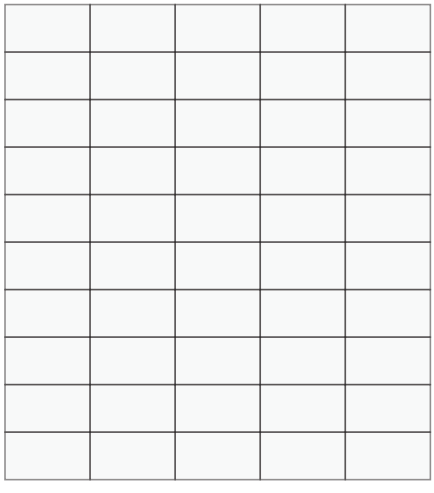

28

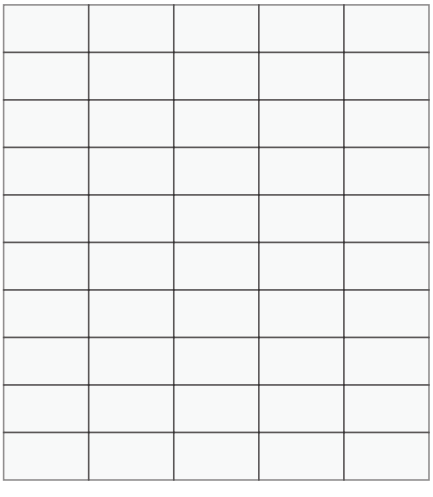

35

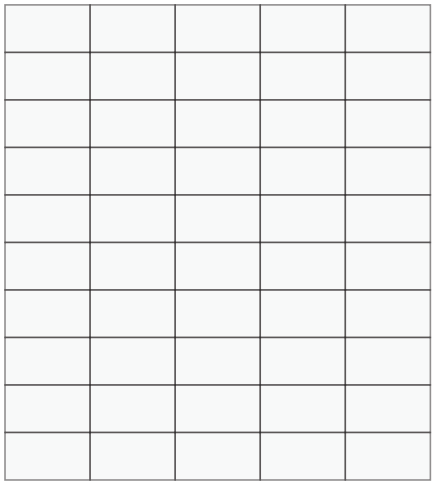

44

Counting up to 50

Draw the correct number of counters in each set

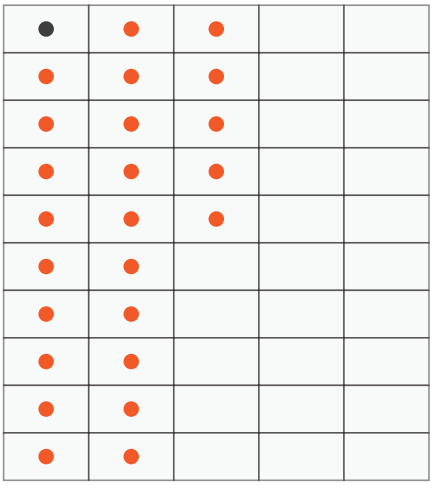

25

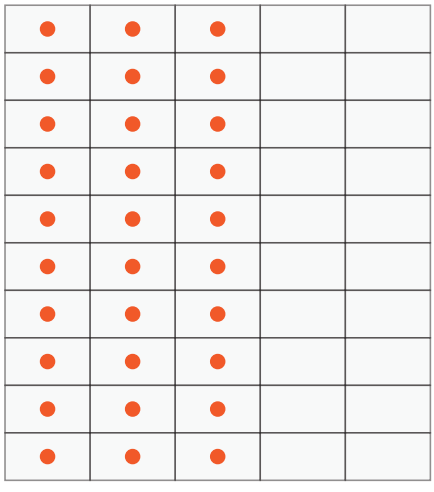

30

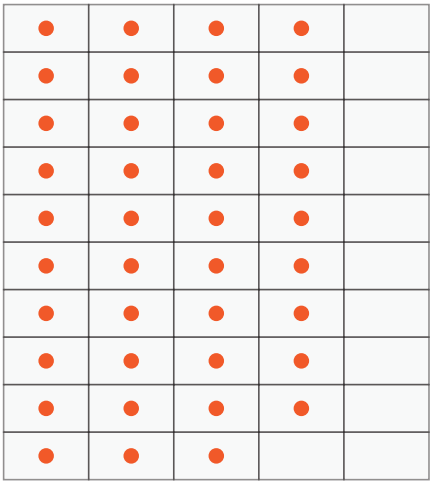

39

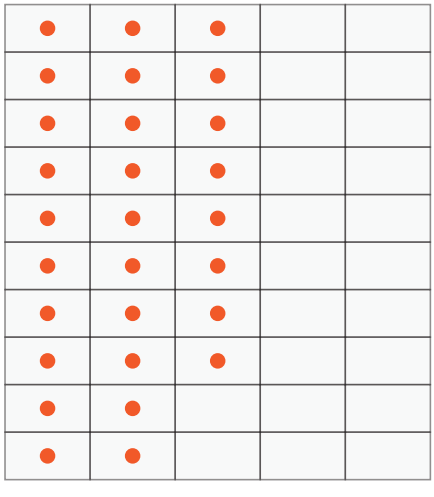

28

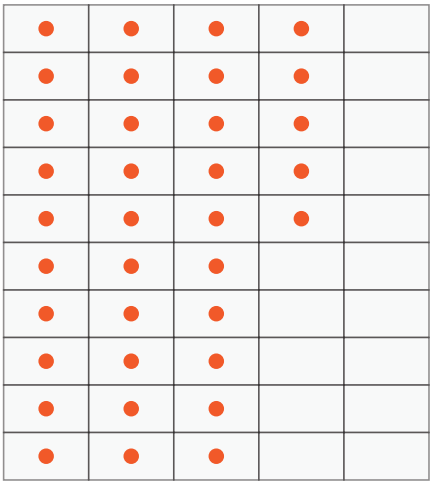

35

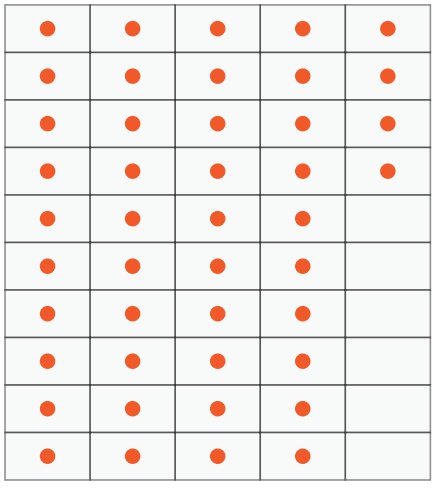

44