What time is it?

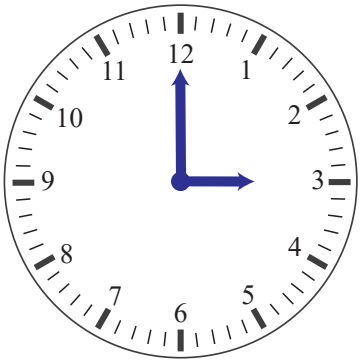

Fill in the blanks, use *o' clock and half past*.

What time is it on the clock? _____

What time is it in 1 hour? _____

What time is it in 2 hours? _____

What time was it 1 hour ago? _____

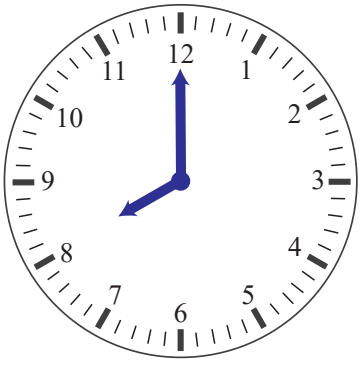

What time is it on the clock? _____

What time is it in 1 hour? _____

What time is it in 3 hours? _____

What time was it 2 hours ago? _____

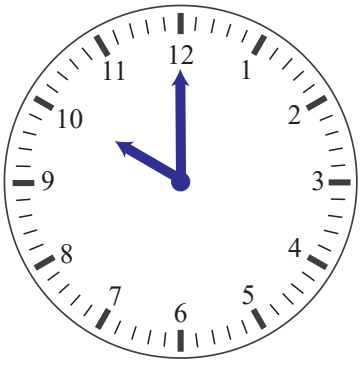

What time is it on the clock? _____

What time is it in 2 hours? _____

What time is it in 3 hours? _____

What time was it 2 hours ago? _____

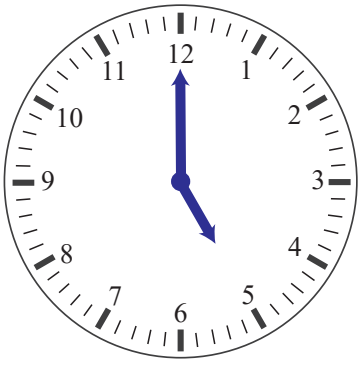

What time is it on the clock? _____

What time is it in half an hour? _____

What time is it in 12 hours? _____

What time was it 4 hours ago? _____

What time is it?

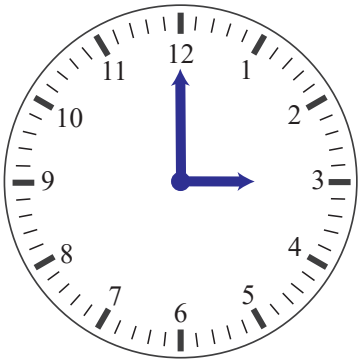

Fill in the blanks, use *o' clock and half past*.

What time is it on the clock? 3 o' clock

What time is it in 1 hour? 4 o' clock

What time is it in 2 hours? 5 o' clock

What time was it 1 hour ago? 2 o' clock

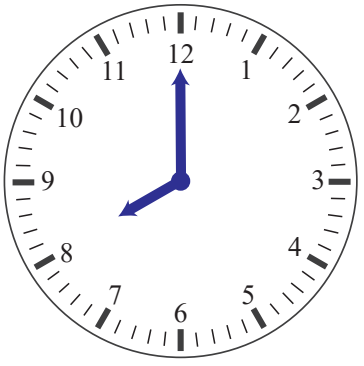

What time is it on the clock? 8 o' clock

What time is it in 1 hour? 9 o' clock

What time is it in 3 hours? 11 o' clock

What time was it 2 hours ago? 6 o' clock

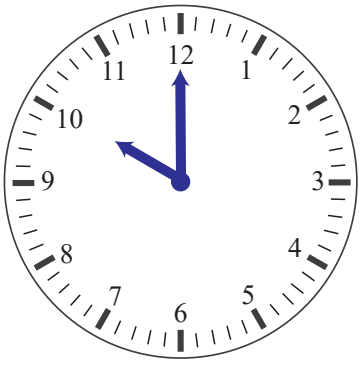

What time is it on the clock? 10 o' clock

What time is it in 2 hours? 12 o' clock

What time is it in 3 hours? 1 o' clock

What time was it 2 hours ago? 8 o' clock

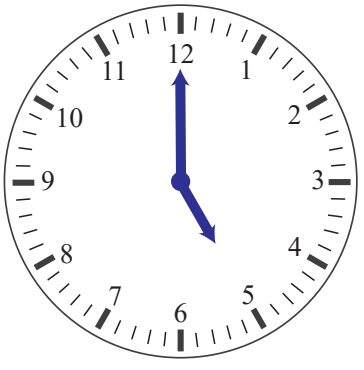

What time is it on the clock? 5 o' clock

What time is it in half an hour? half past 5

What time is it in 12 hours? 5 o' clock

What time was it 4 hours ago? 1 o' clock