Groups of 6 and 7

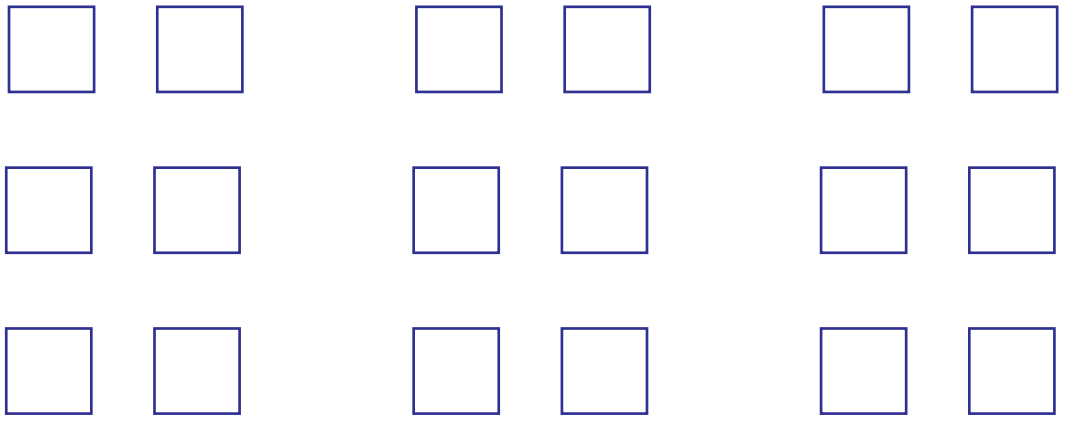

Circle groups of 6 squares

How many squares are there in total ? _____

How many groups of 6 squares can you make ? _____

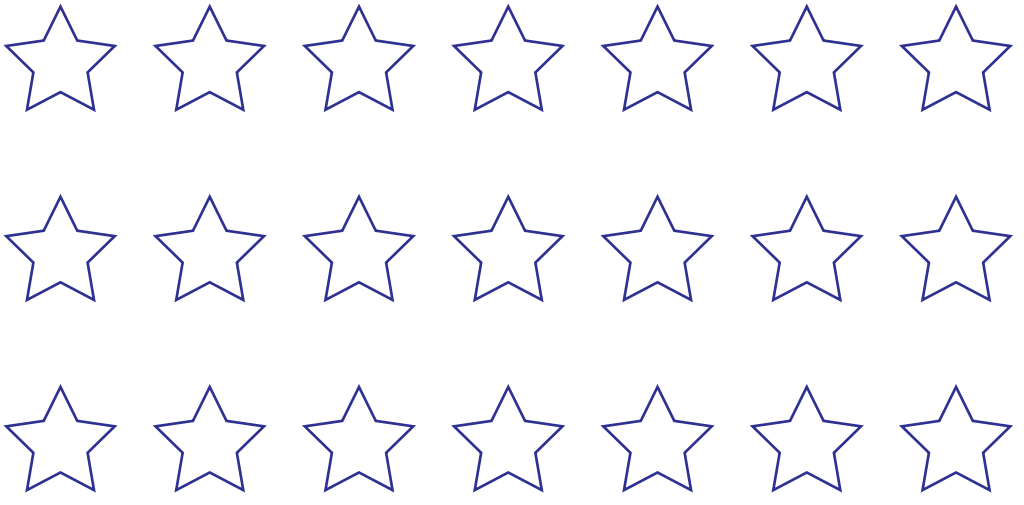

Circle groups of 7 stars

How many stars are there in total ? _____

How many groups of 7 stars can you make ? _____

Groups of 6 and 7

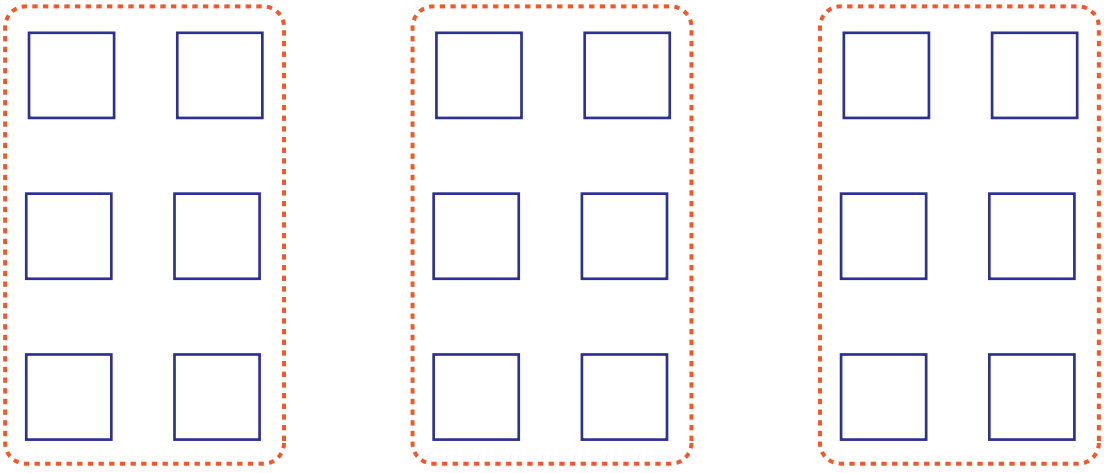

Circle groups of 6 squares

How many squares are there in total ? 18

How many groups of 6 squares can you make ? 3

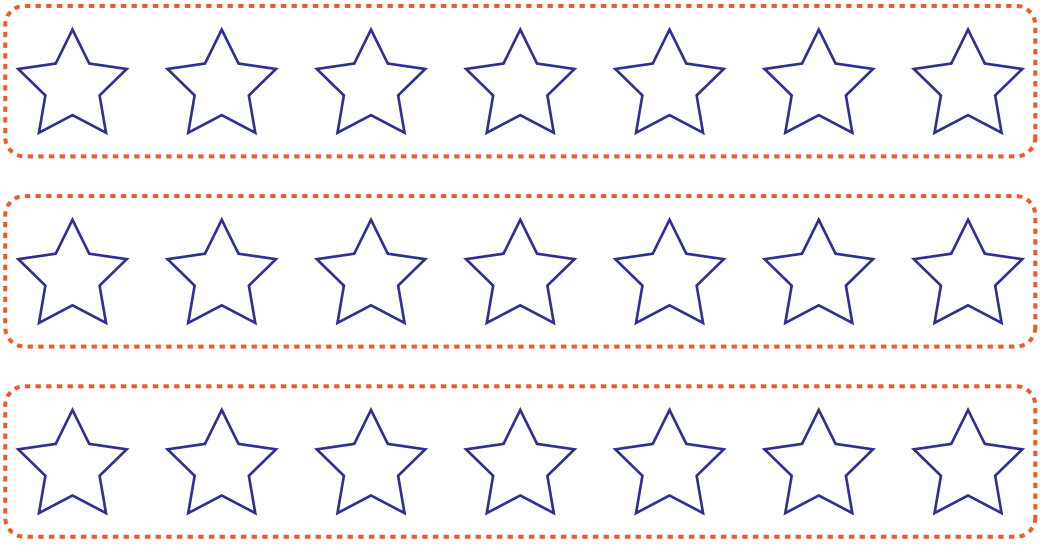

Circle groups of 7 stars

How many stars are there in total ? 21

How many groups of 7 stars can you make ? 3