Coins in my Piggy Bank

Name: _____ Score: _____

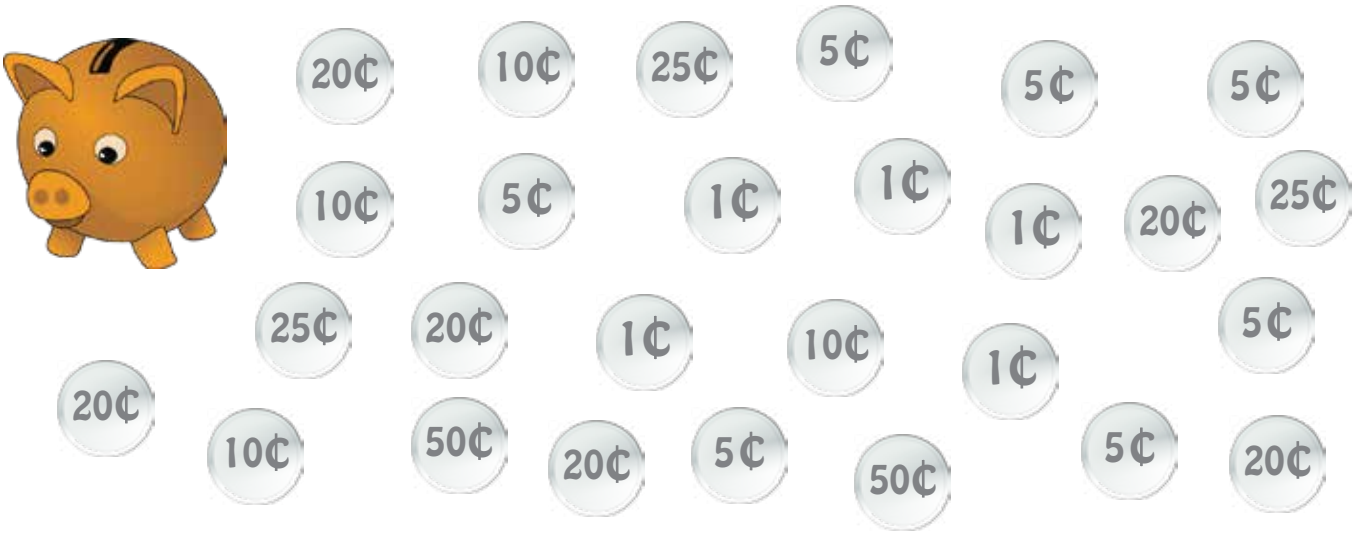

Yesterday I emptied my piggy bank to see how much money I had saved this year. The following coins came out of it. Use the information to answer the questions

1) Complete the data table

1¢	5¢	10¢	20¢	25¢	50¢
5					

2) How many 5 cent coins did I have?

3) How many 25 cent coins did I have?

4) Which coin did I have the most of?

5) How many coins were worth more than 20 cents?

6) How many coins did I have in total?

copyright: www.mathinenglish.com

Answers

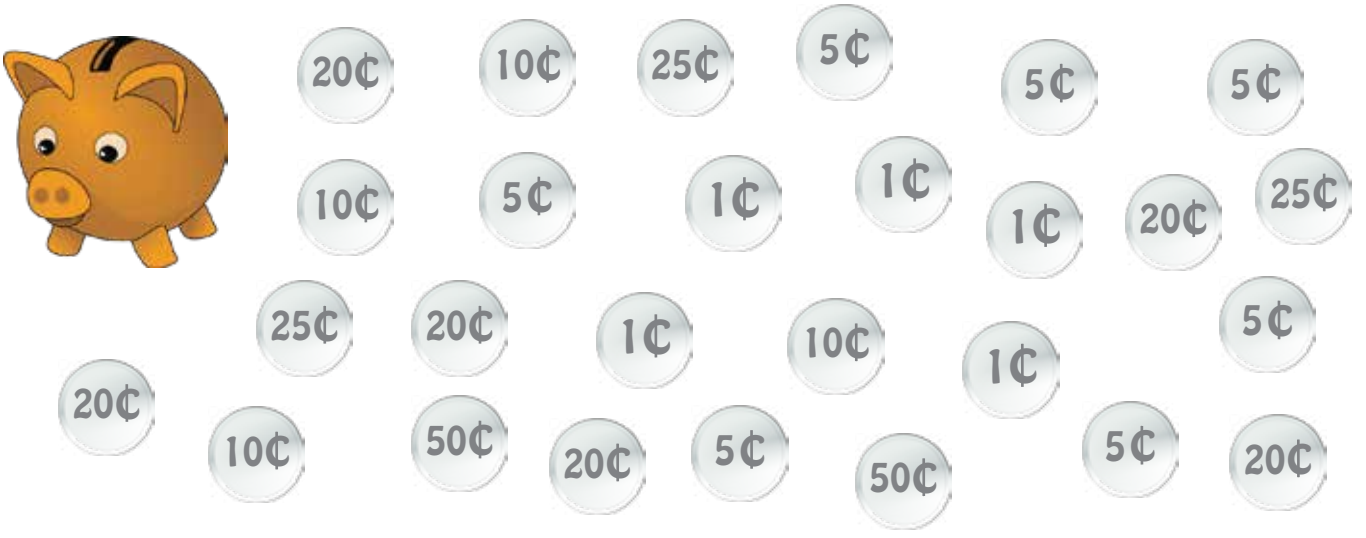

Yesterday I emptied my piggy bank to see how much money I had saved this year. The following coins came out of it. Use the information to answer the questions

1) Complete the data table

1¢	5¢	10¢	20¢	25¢	50¢
5	7	4	6	3	2

2) How many 5 cent coins did I have?

7 coins

3) How many 25 cent coins did I have?

3 coins

4) Which coin did I have the most of?

5 cent coin

5) How many coins were worth more than 20 cents?

5 coins

6) How many coins did I have in total?

27 coins

copyright: www.mathinenglish.com