Making 15

Name: _____ Class: _____

Find different ways to make 15 and use two colors to show your workings.

1) 10 + 5 = 15

2) 9 + = 15

3) 12 + = 15

4) 8 + = 15

5) 14 + = 15

6) 13 + = 15

7) 6 + = 15

8) 15 + = 15

copyright: www.mathinenglish.com

Answers

Find different ways to make 10 and use two colors to show your workings.

1)

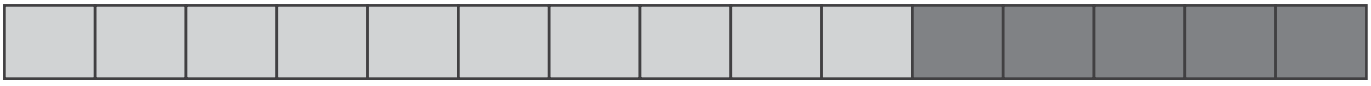

10 + 5 = 15

2)

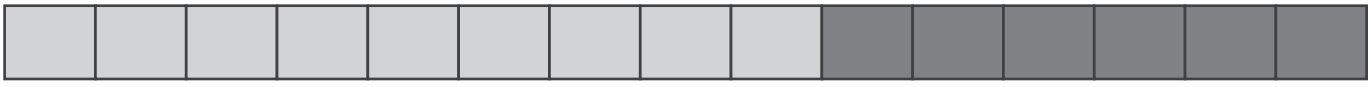

9 + 6 = 15

3)

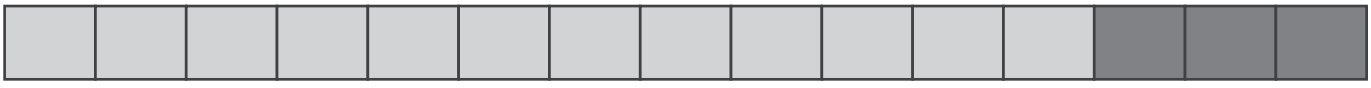

12 + 3 = 15

4)

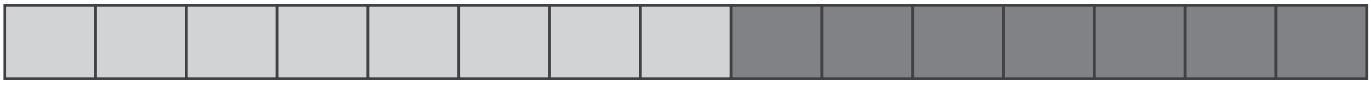

8 + 7 = 15

5)

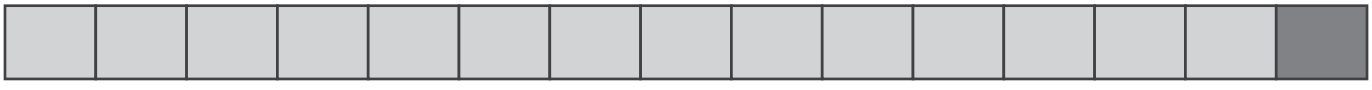

14 + 1 = 15

6)

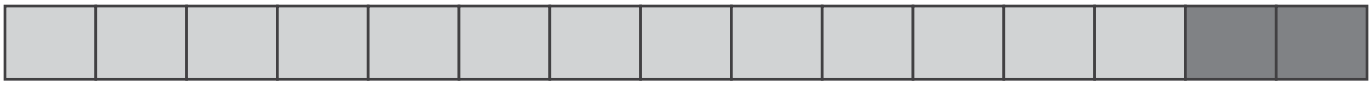

13 + 2 = 15

7)

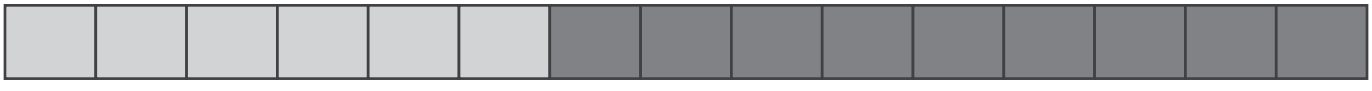

6 + 9 = 15

8)

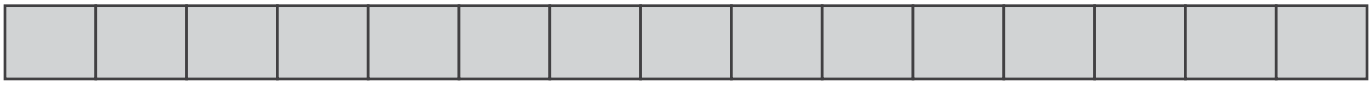

15 + 0 = 15

copyright: www.mathinenglish.com