Which one is Heavier?

Name: _____ Class: _____

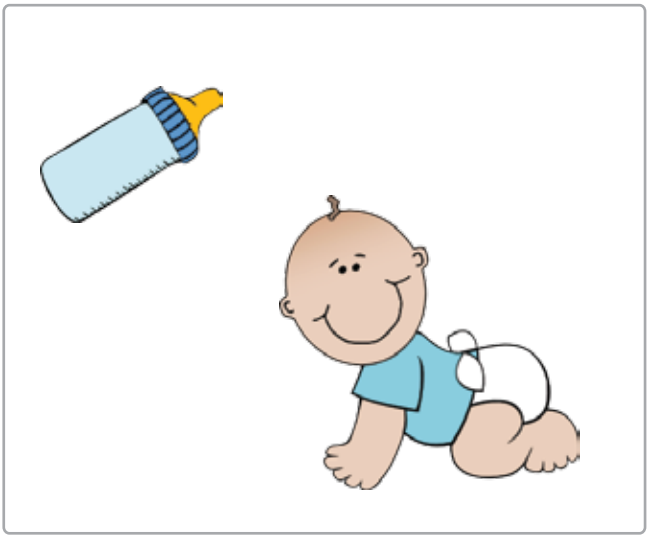

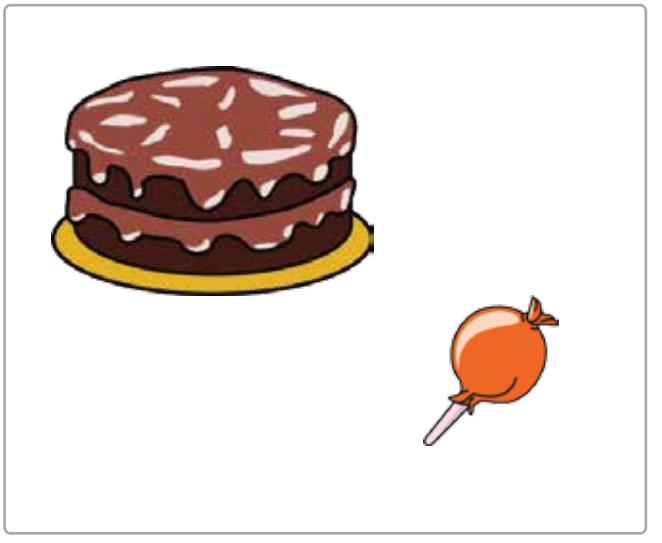

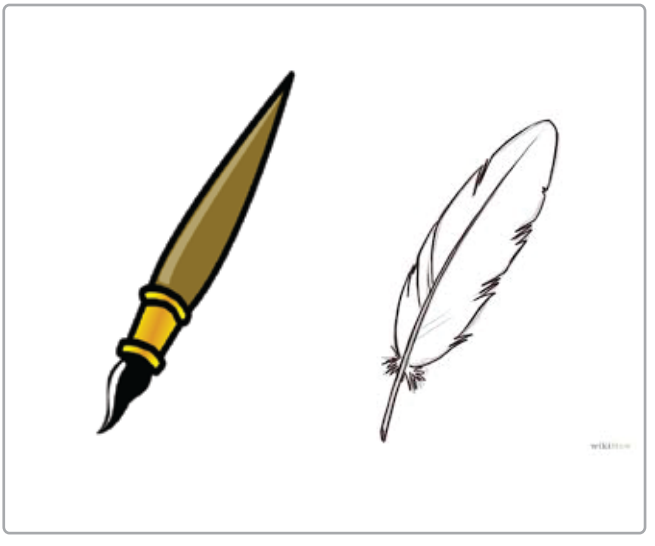

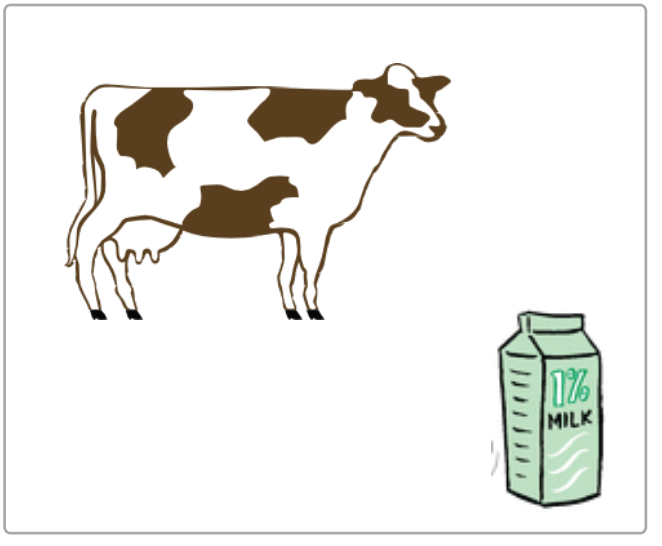

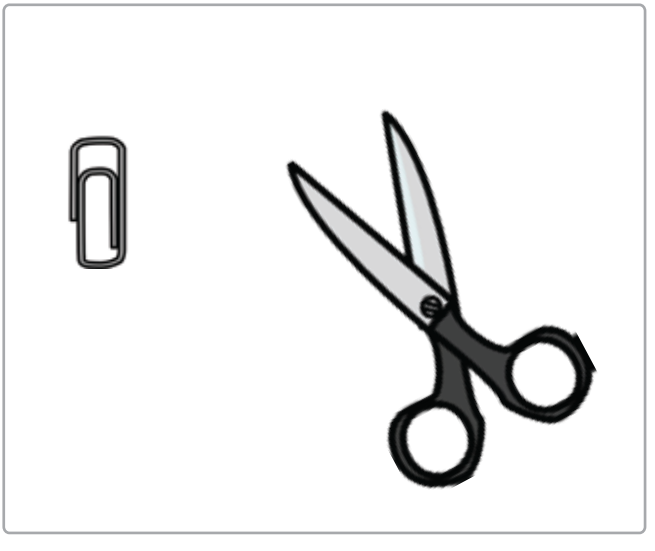

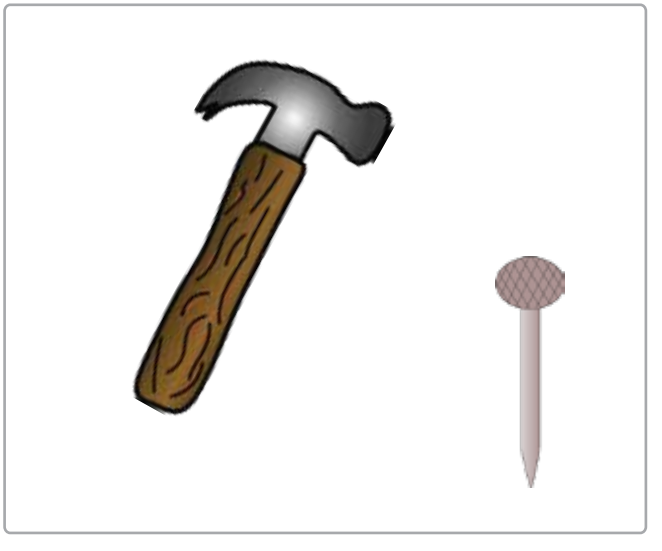

Circle the heavier objects

copyright: www.mathinenglish.com

Answers

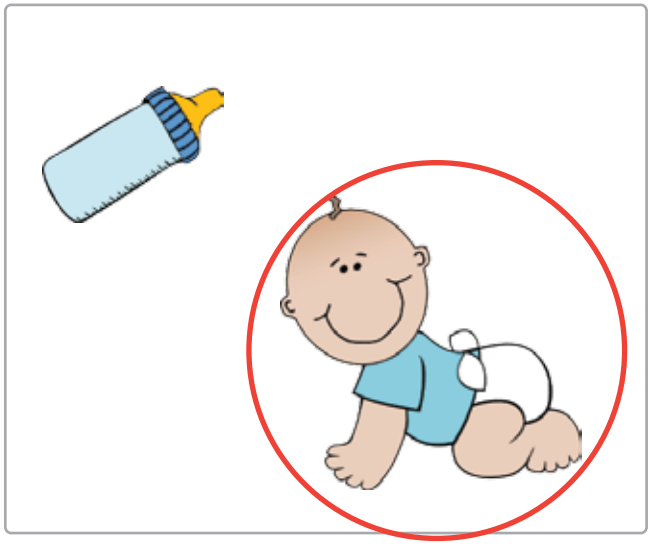

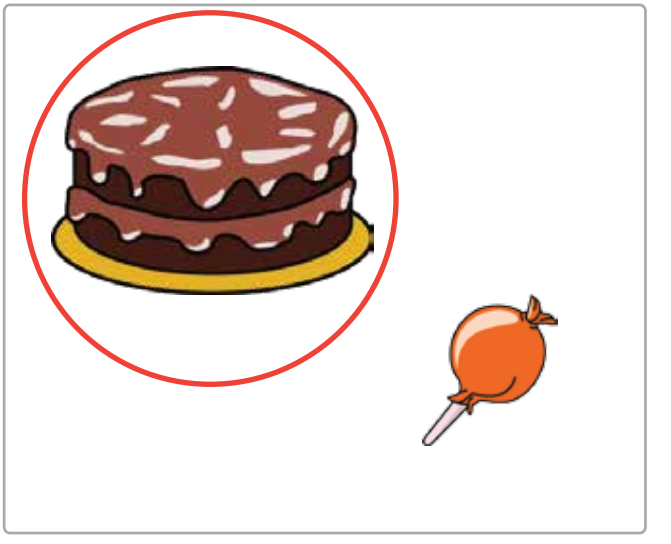

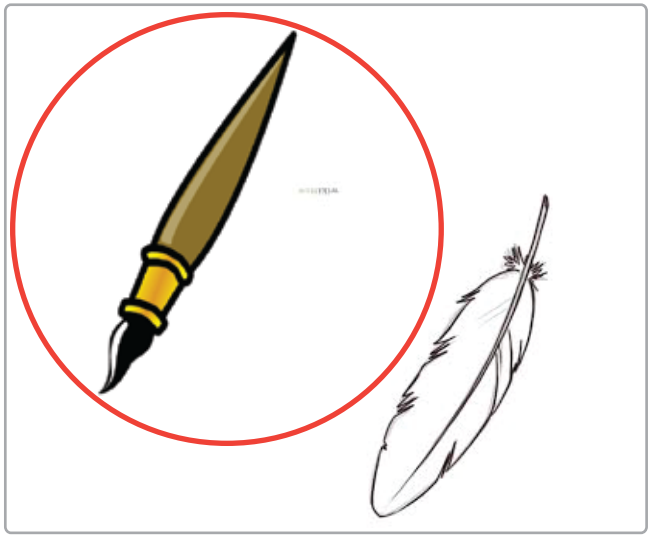

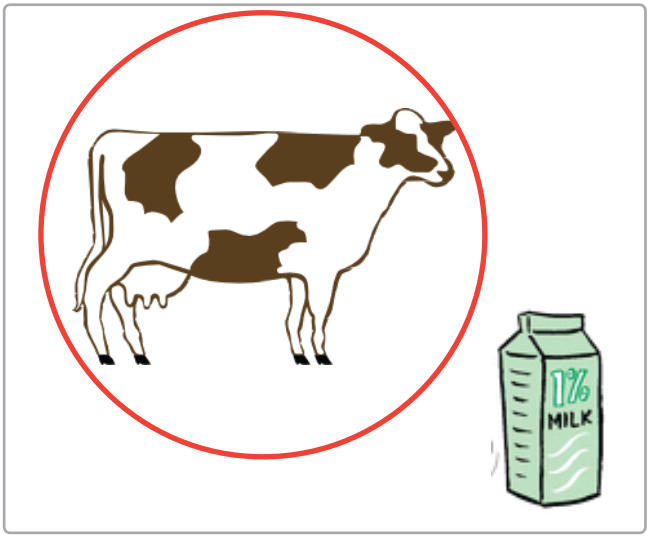

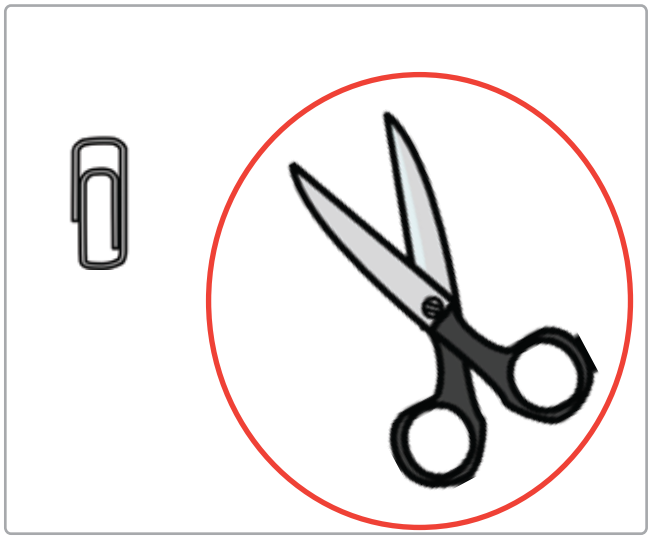

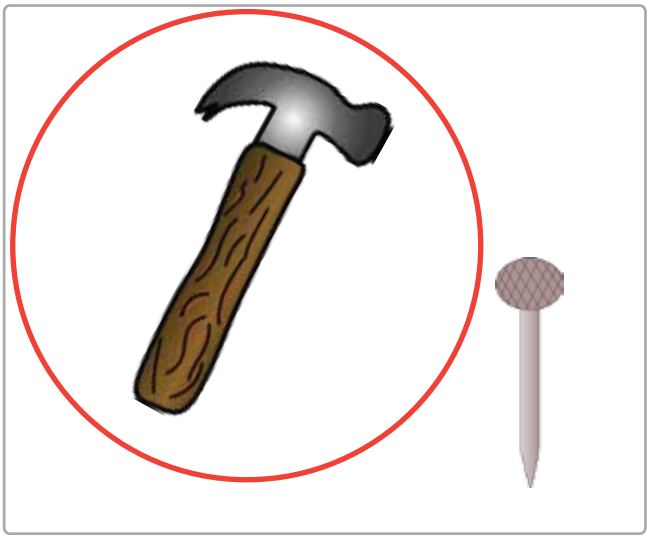

Circle the heavier objects

copyright: www.mathinenglish.com