Comparing Cars

Name: _____ Class: _____

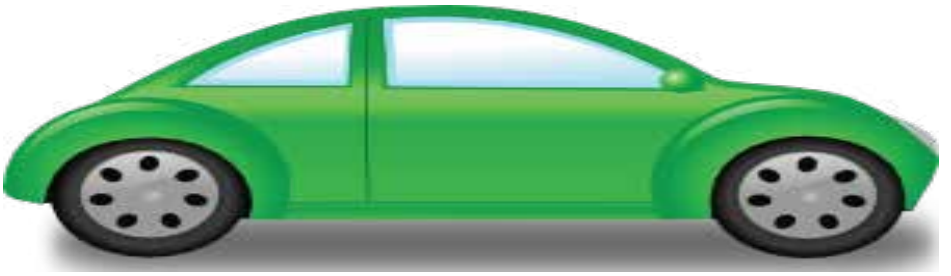

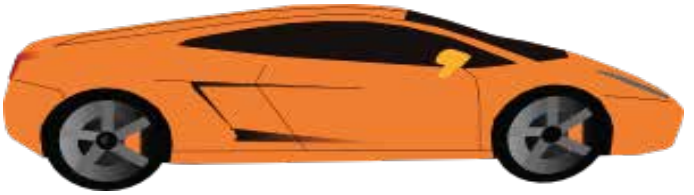

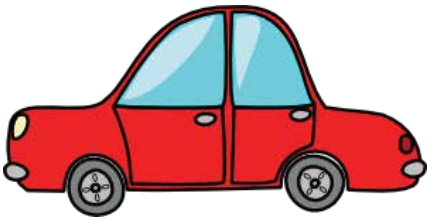

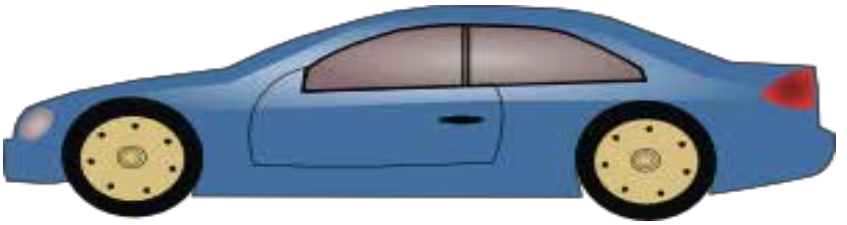

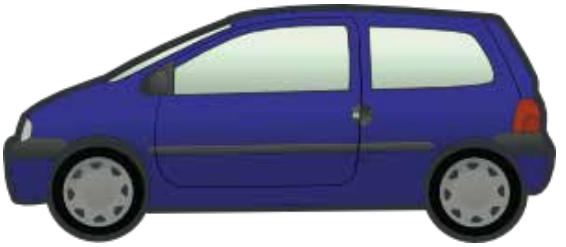

Compare the length of the following cars and order them from 1 to 5.
1 stands for the longest car and 5 for the shortest

copyright: www.mathinenglish.com

Answers

Compare the length of the following cars and order them from 1 to 5.
1 stands for the longest car and 5 for the shortest.

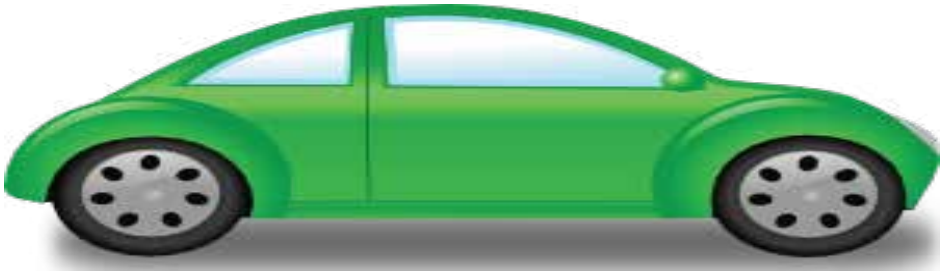

1

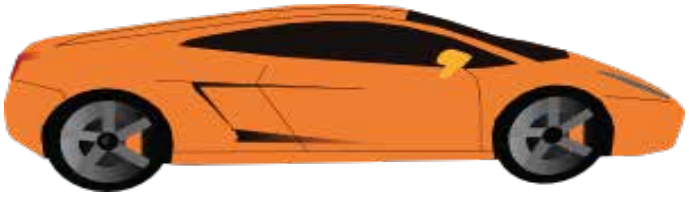

3

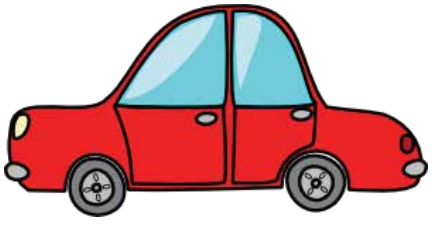

5

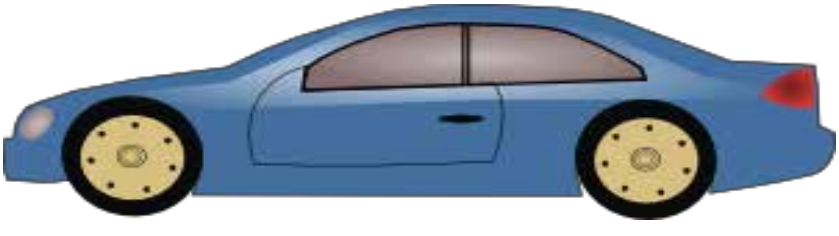

2

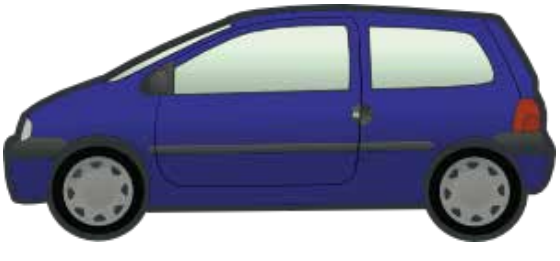

4

copyright: www.mathinenglish.com