Making 10

Name: _____ Score: _____

Find different ways to make 10 and color the blocks to show your workings.

1)

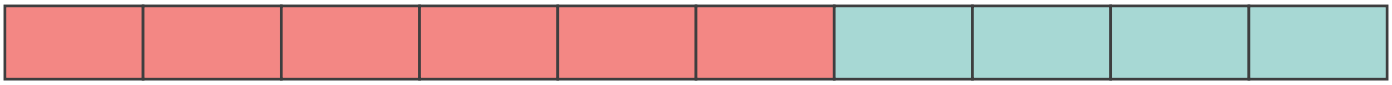

6 + 4 = 10

2) 5 + = 10

3) 3 + = 10

4) 2 + = 10

5) + 9 = 10

6) + 3 = 10

7) 4 + = 10

8) + 1 = 10

copyright: www.mathinenglish.com

Answers

Find different ways to make 10 and color the blocks to show your workings.

1)

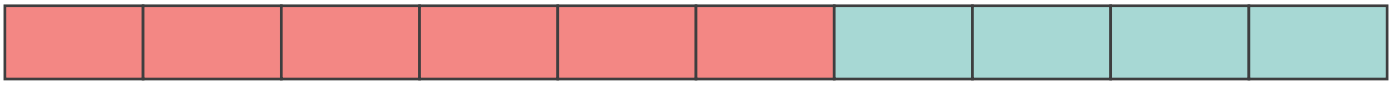

6 + 4 = 10

2)

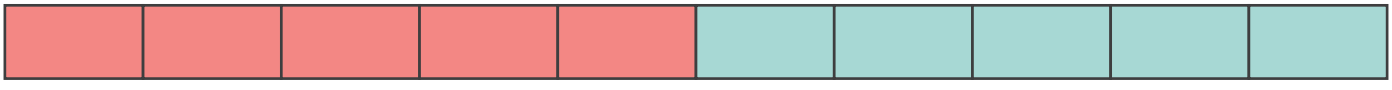

5 + 5 = 10

3)

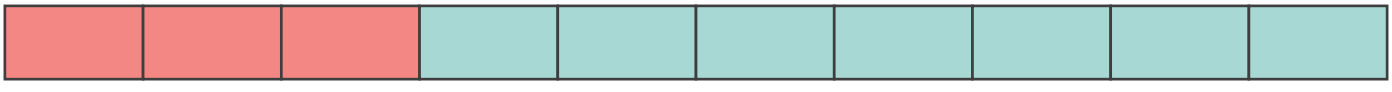

3 + 7 = 10

4)

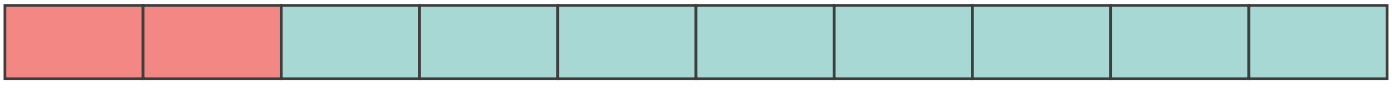

2 + 8 = 10

5)

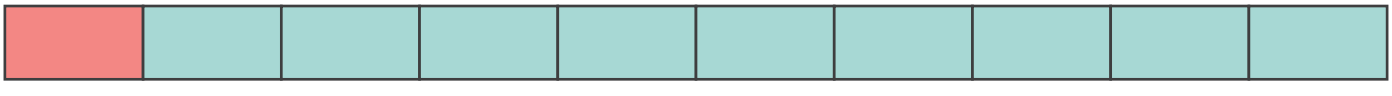

1 + 9 = 10

6)

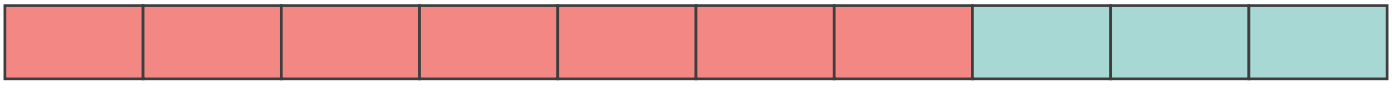

7 + 3 = 10

7)

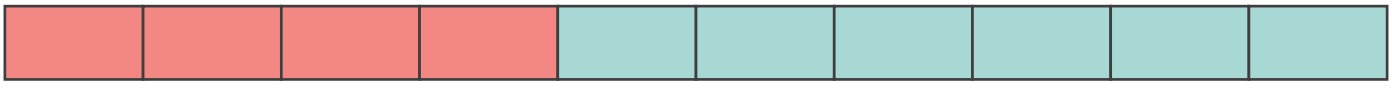

4 + 6 = 10

8)

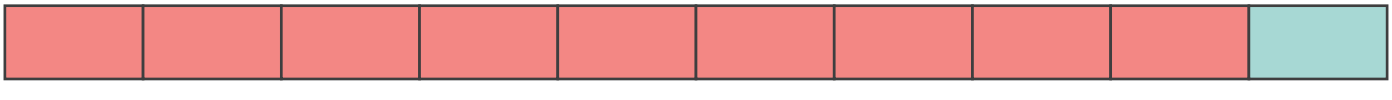

9 + 1 = 10

copyright: www.mathinenglish.com