Number Lines: Sum up to 20

Name: _____ Score: _____

Look at the number lines and complete the addition sentences.

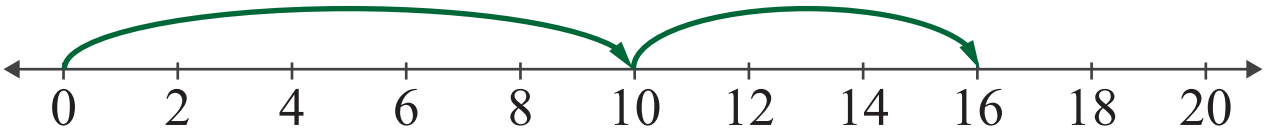

☐ + ☐ = ☐

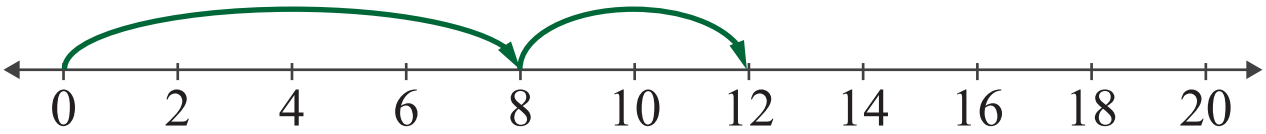

☐ + ☐ = ☐

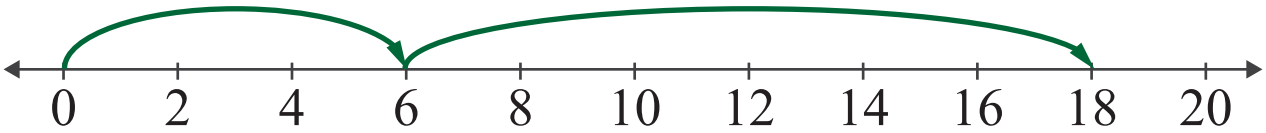

☐ + ☐ = ☐

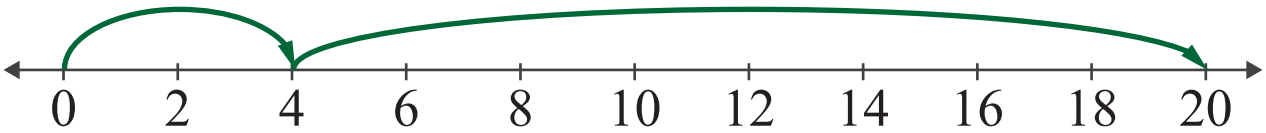

☐ + ☐ = ☐

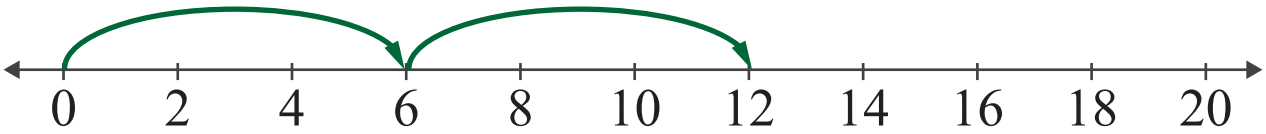

☐ + ☐ = ☐

copyright: www.mathinenglish.com

Answers

Look at the number lines and complete the addition sentences.

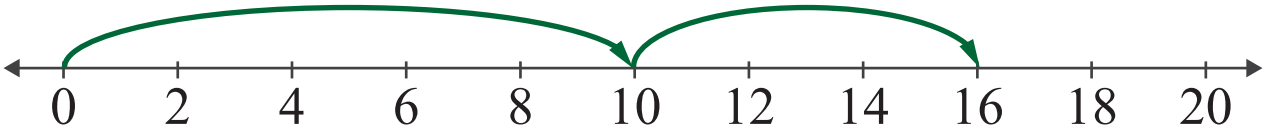

10 + 6 = 16

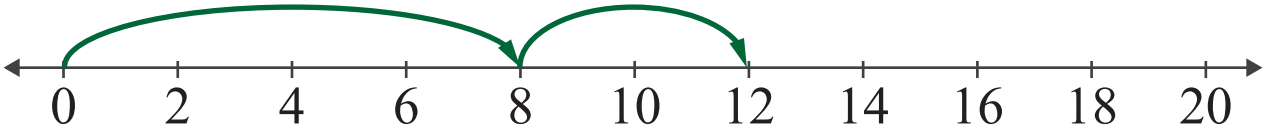

8 + 4 = 12

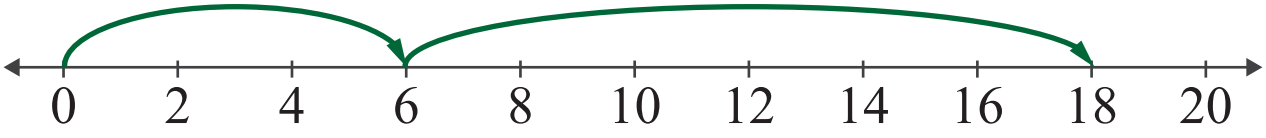

6 + 12 = 18

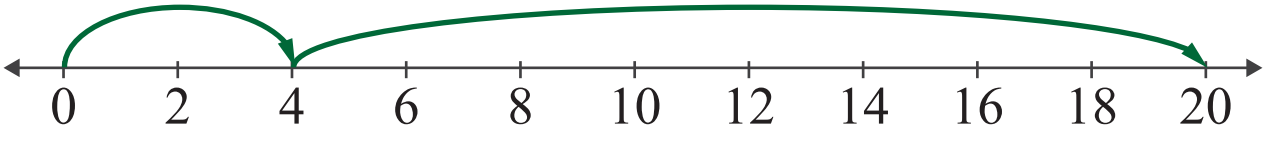

4 + 16 = 20

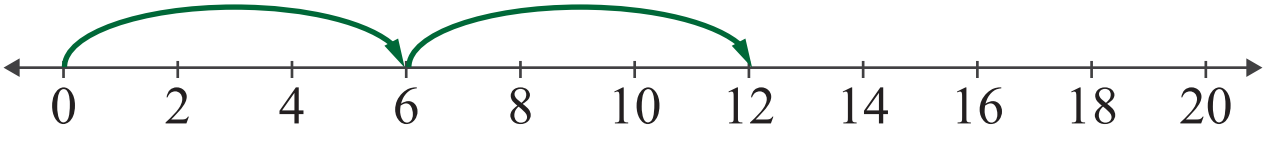

6 + 6 = 12

copyright: www.mathinenglish.com