Grade 4 Measurement Word Problems

Name: _____ Class: _____

Question 1

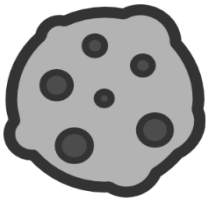

A chocolate cookie has a mass of 12 gram. What is the mass of 50 cookies?

A chocolate cookie has a mass of ____ gram. What is the mass of _____ cookies?

Question 2

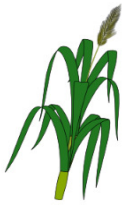

Mrs Lice packed 3kg500g of rice equally into 5 bags. How much rice was there in each bag?

Mrs Lice packed _____ of rice equally into _____ bags. How much rice was there in each bag?

Question 3

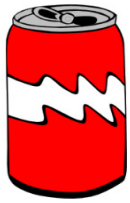

The volume of 1 can of Pepsi is 400 ml. What is the volume of 10 cans?

The volume of ____ can of Pepsi is _____ ml. What is the volume of _____ cans?

Question 4

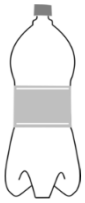

A bottle of water has a volume of 0.75 liters. What is the volume of 5 bottles?

A bottle of water has a volume of _____ liters. What is the volume of _____ bottles?

Question 5

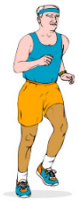

Ahmed runs 1.6km every day. How far does he run in 5 days?

Ahmed runs _____ every day.
How far does he run in _____ days?

Answers

Q 1 : 600 grams

Q 2 : 700 grams

Q 3 : 4 liters

Q 4 : 3 liters 750 milliliters

Q 5 : 8 kilometers